


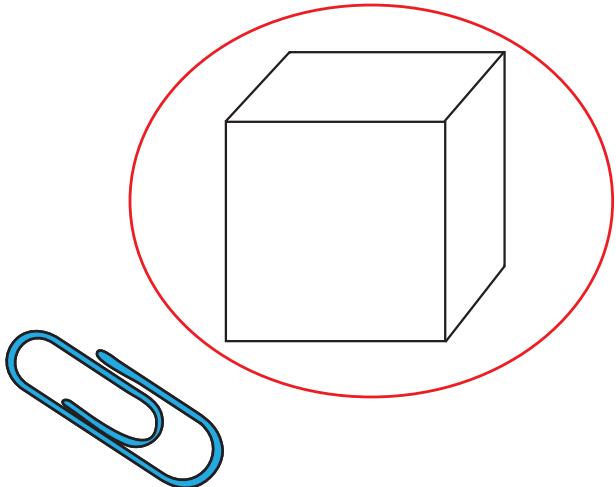


Name: _____

Date: _____

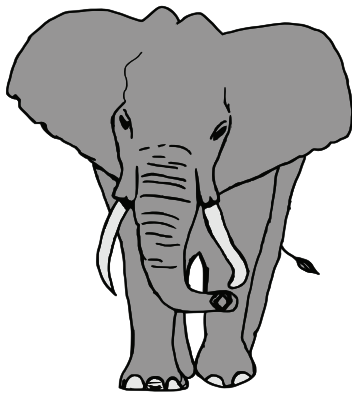
Answer Key

Spring Math Assessment: Measurement

Directions: Circle the object in each pair that is heavier. Color the object in each pair that is lighter.

Directions: Draw something that is lighter than the elephant.

	<p>Student answers will vary</p>
-------------------------------------------------------------------------------------	-----------------------------------------