Spider Web Angles

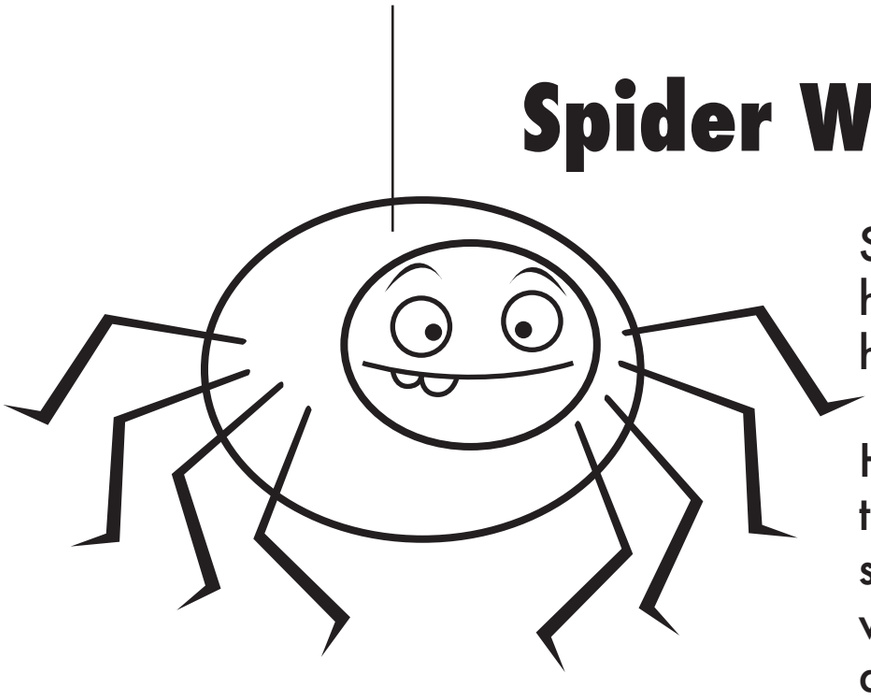

Simon the spider is having trouble making his webs.

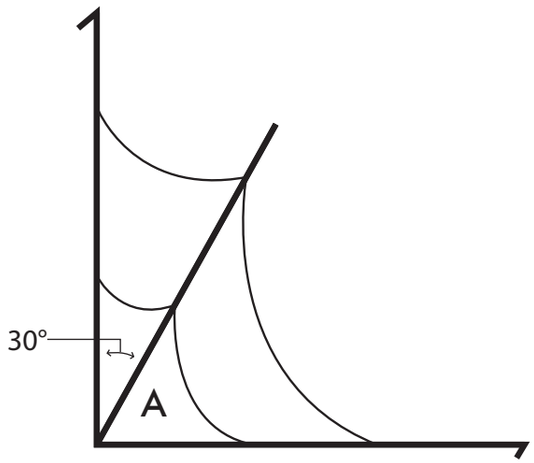

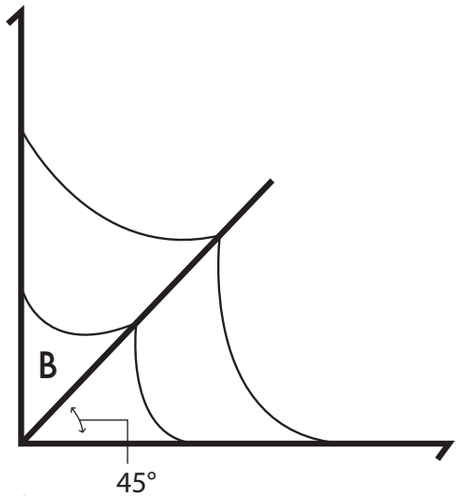

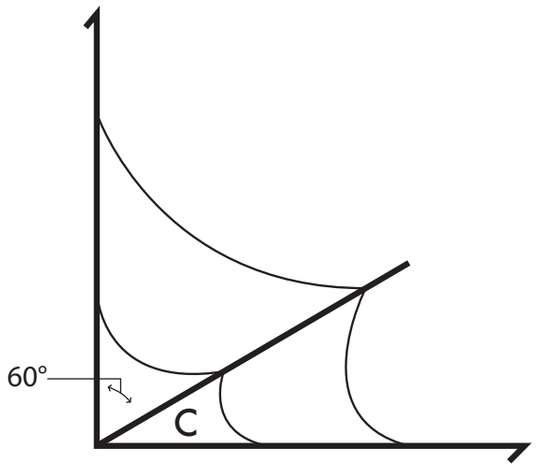

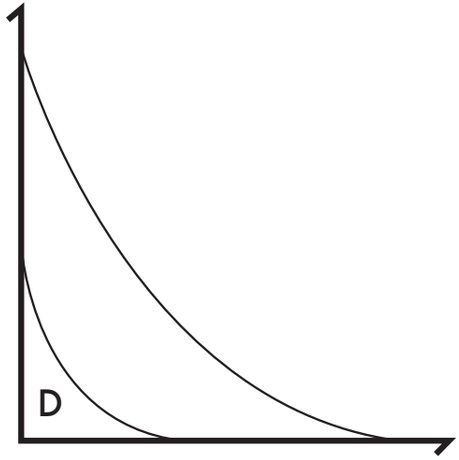

He likes his web angles to be a perfect 90° angle, so help him figure out what the missing angles are for each of his webs.

A: 60° B: 45° C: 30° D: 90°

© ThuVienTiengAnh.Com