ANSWER SHEET

Shape Up

Draw a line to match each **solid figure** to its name.

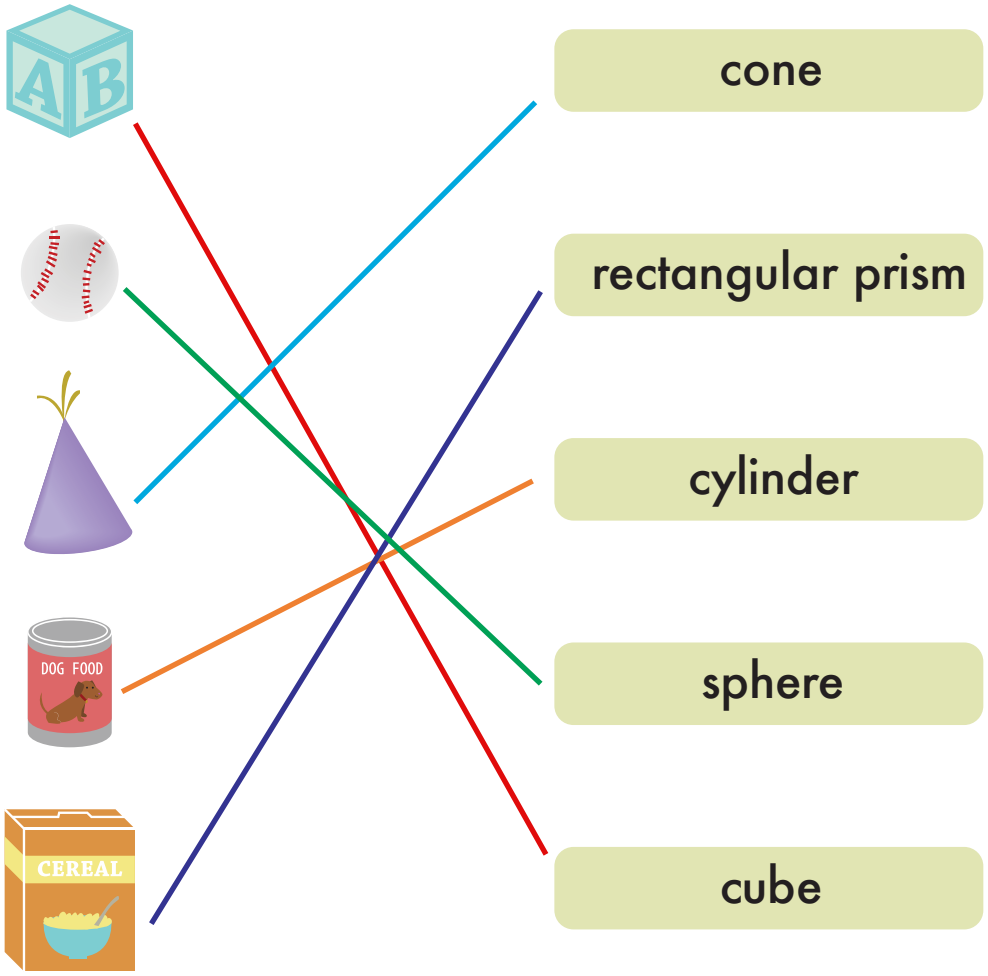

Identify **three** solid figures in the drawing.

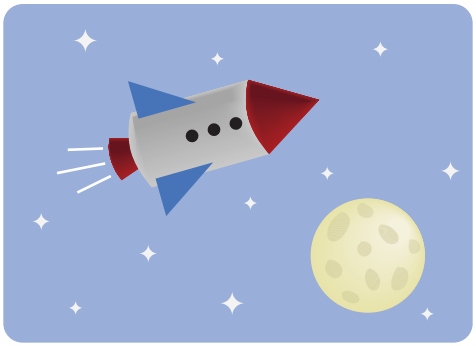

cone

sphere

cylinder

© ThuVienTiengAnh.Com