Solid Geometry

Shapes Within Shapes

Did you know that many 3-D shapes are made of 2-D shapes? Look at the 3-D shapes below. Write which 2-D shapes, and how many, you can see!

3-D Shape	2-D Shapes
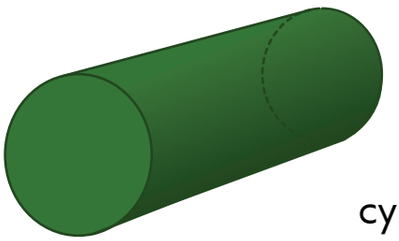 cylinder	2 circles
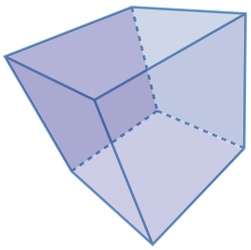 cube	6 squares
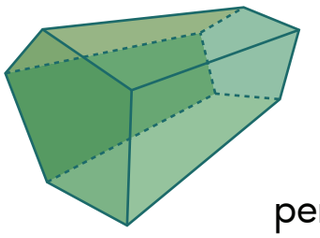 pentagonal prism	2 pentagons, 5 rectangles
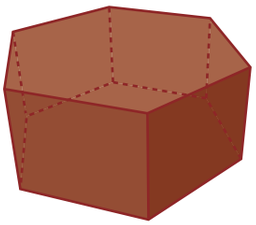 hexagonal prism	2 hexagons, six rectangles
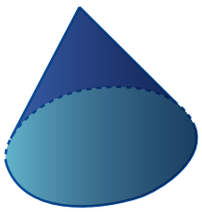 cone	1 circle

© ThuVienTiengAnh.Com