Endpoints, Line Segments and Angles Answers

Most shapes have endpoints, line segments and angles.

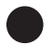

endpoint

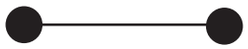

line segment

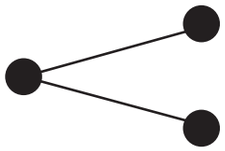

angle

Finish the chart by counting the endpoints, line segments and angles.

Shape	Number of Endpoints	Number of Line Segments	Number of Angles
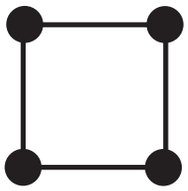 square	4	4	4
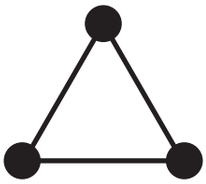 triangle	3	3	3
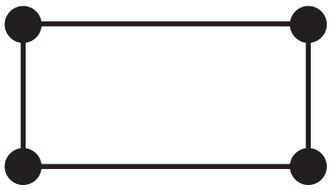 rectangle	4	4	4
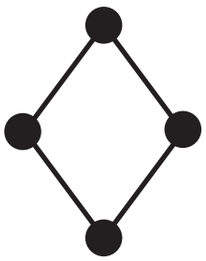 diamond	4	4	4
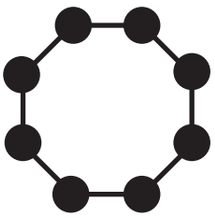 octagon	8	8	8

© ThuVienTiengAnh.Com