Name _____ Date _____

Reading a Thermometer in Degrees Fahrenheit

answers

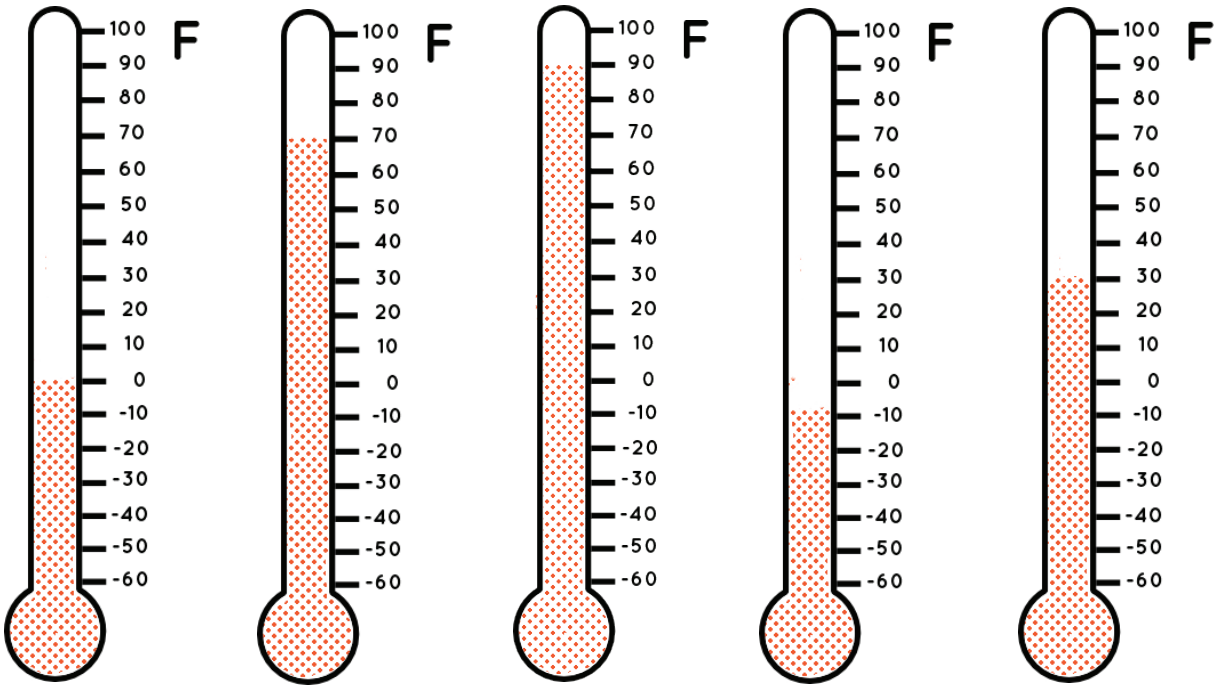

Write the temperature shown on the thermometer.

0° 70° 90° -10° 30°

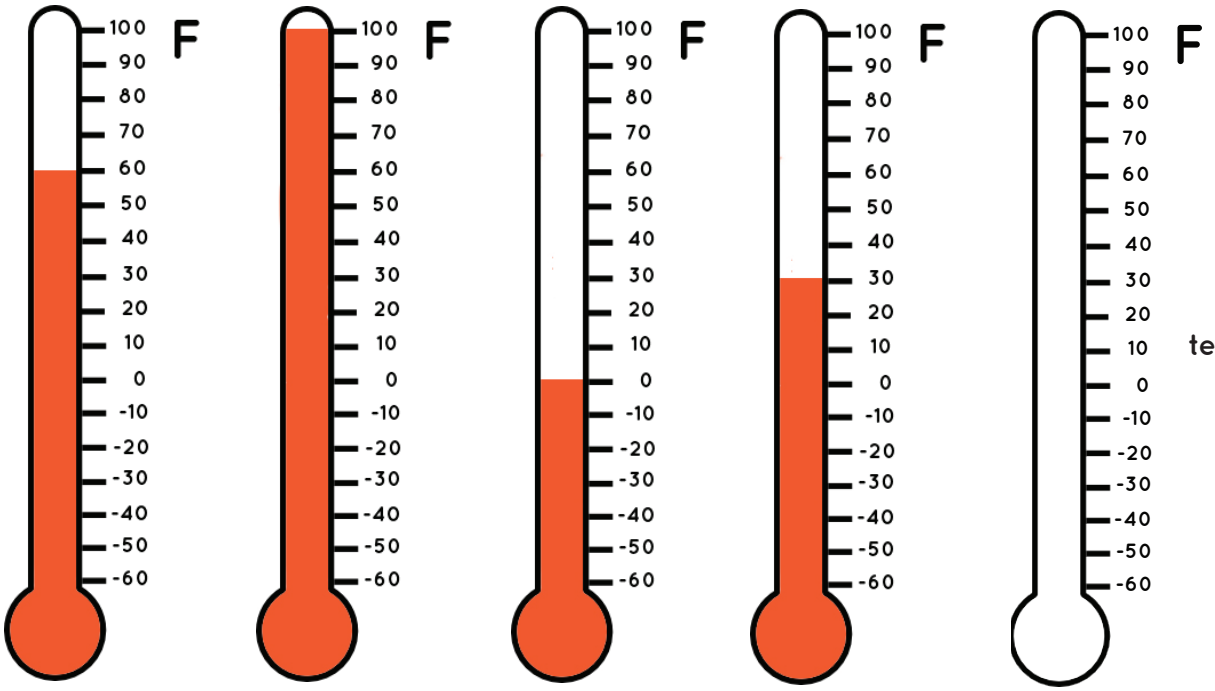

Color the thermometer to show the correct temperature.

60° 100° 0° 30°

What is the temperature outside?

answers will vary

© ThuVienTiengAnh.Com