PROPERTIES OF PARALLELOGRAMS

Solve for x using your knowledge of parallelogram.

EXAMPLE:

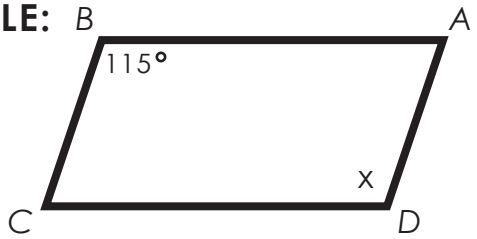

x = 115°

1.

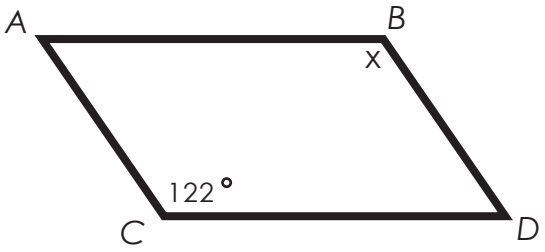

x = 122°

2.

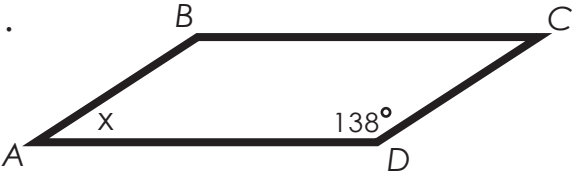

x = 42°

3.

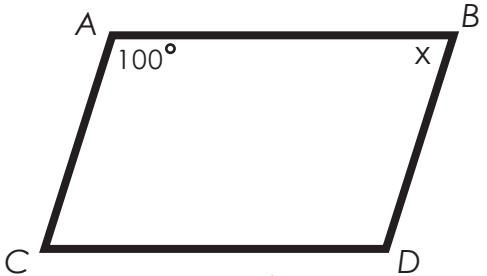

x = 80°

4.

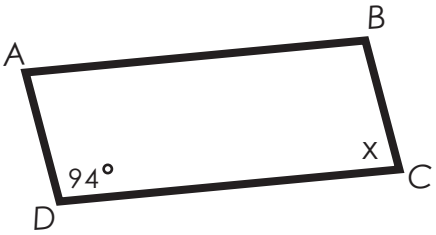

x = 86°

5.

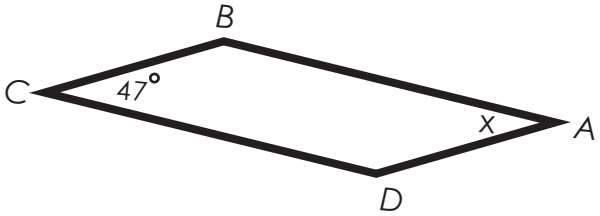

x = 47°

6.

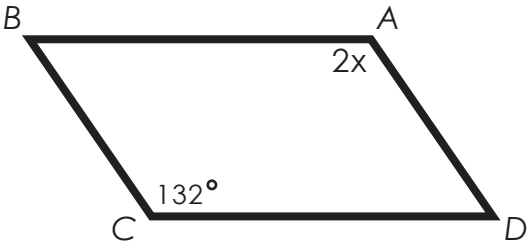

x = 66°

7.

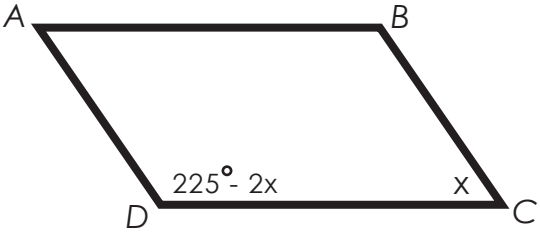

x = 45°

© ThuVienTiengAnh.Com