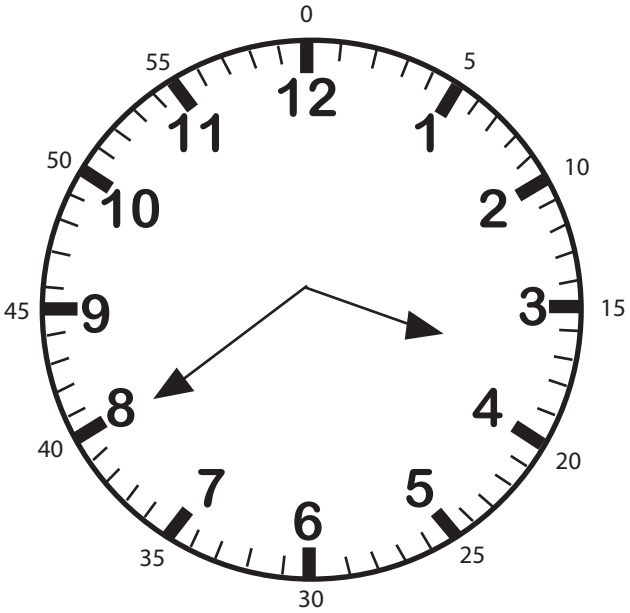

How To Tell Time

There are 60 minutes in 1 hour.

1. First look at where the short hand is.
   It is between the 3 and 4.
   So it is sometime during 3 o'clock.

2. What number, between 1-59 is the long hand pointing to? It is pointing to the 8 which is 40 minutes.

3. The time is 3:40

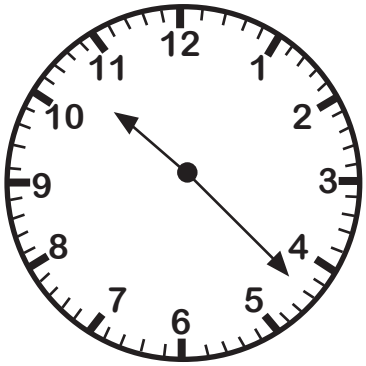

Practice reading time by writing down the correct time for each clock below.

10:22

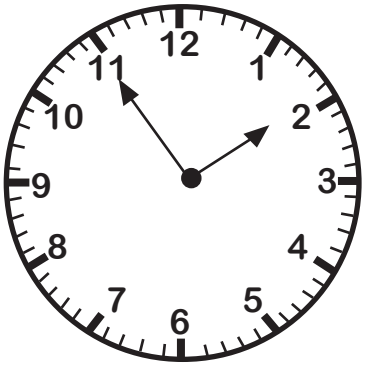

1:55

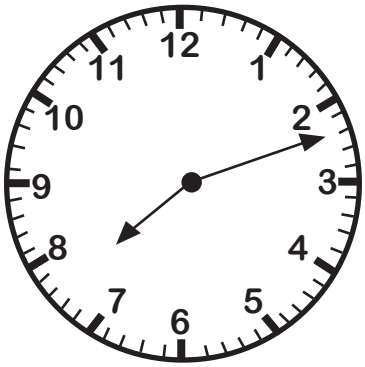

7:12

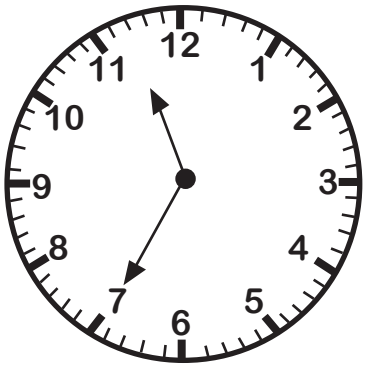

11:35

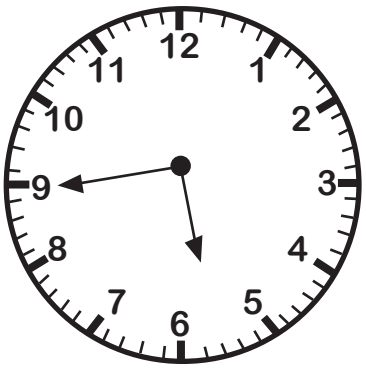

5:45

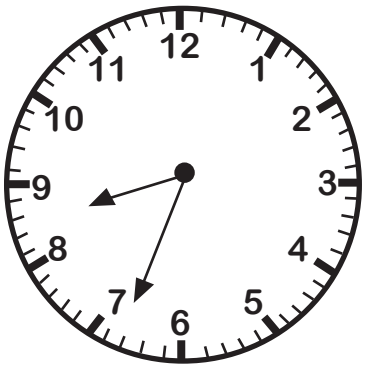

8:33

© ThuVienTiengAnh.Com