Answers

Graph Practice

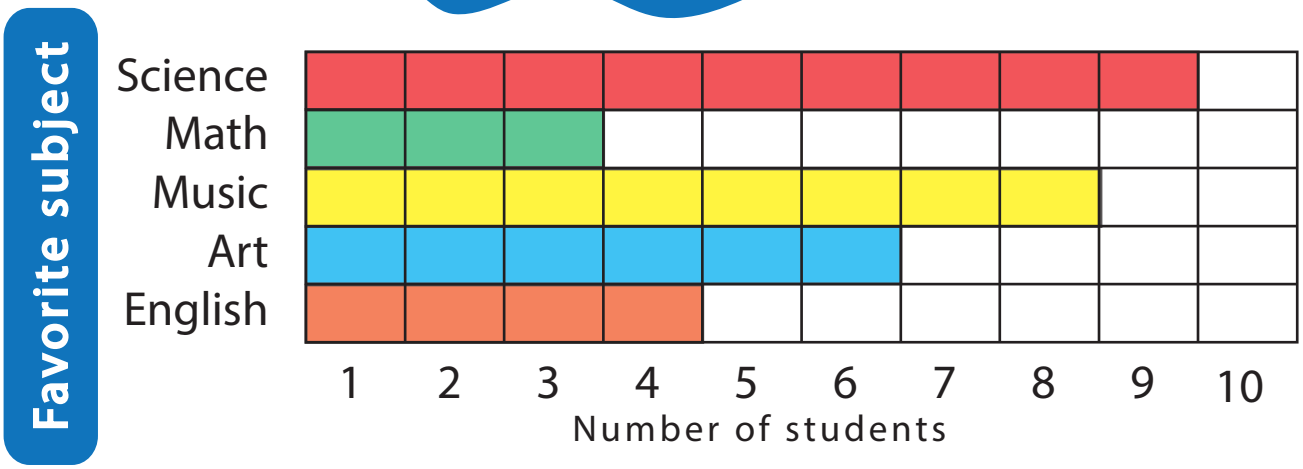

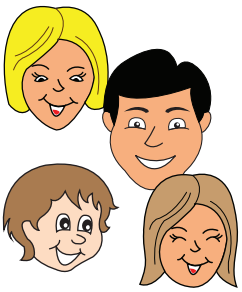

1. What subject do the students like the most? Science
2. What subject do the students like the least? Math
3. What subject is the students' second choice? Music
4. How many students like art? 6
5. How many students like English? 4

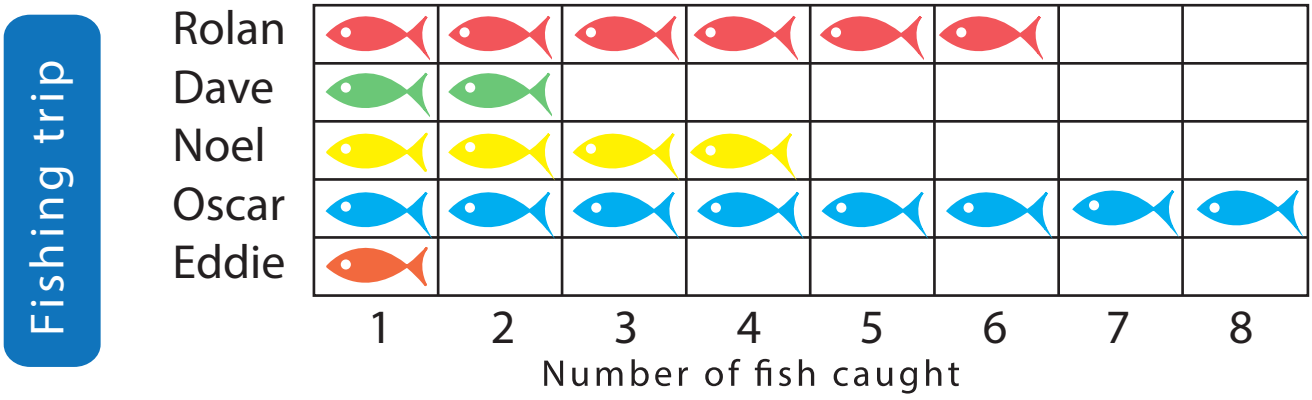

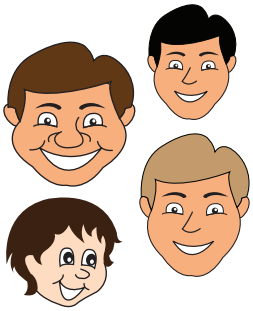

1. Who caught the most fish? Oscar
2. Who caught the least fish? Eddie
3. What is the highest number of fish caught? 8
4. How many fish did Eddie catch? 1
5. What is the total number of fish caught? 21

© ThuVienTiengAnh.Com