Name _____ Date _____

Polygon Practice

ANSWER SHEET

1. Look at each of the polygons below. Then write the name of each shape on the line.

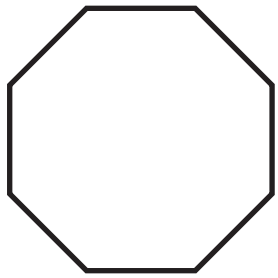

octagon

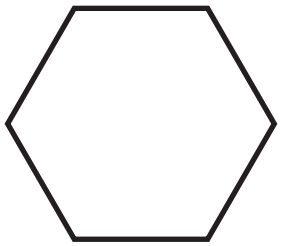

hexagon

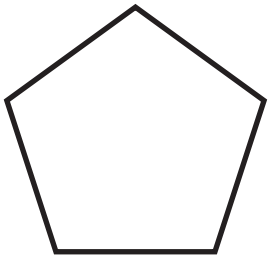

pentagon

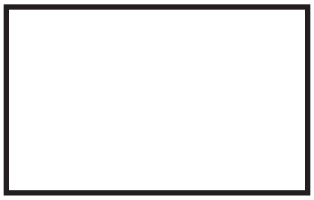

rectangle

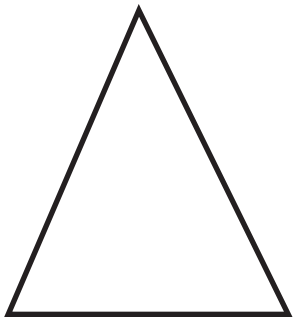

triangle

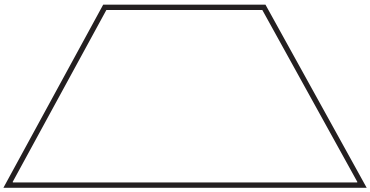

trapezoid

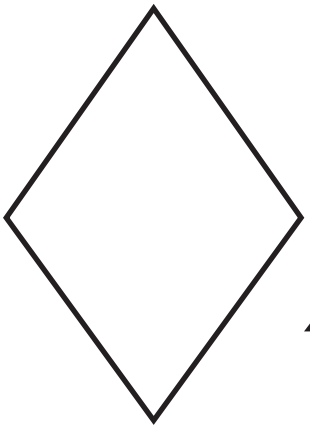

rhombus

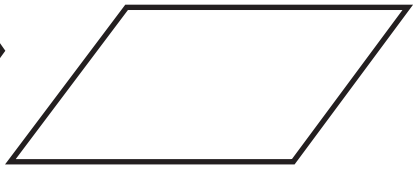

parallelogram

2.

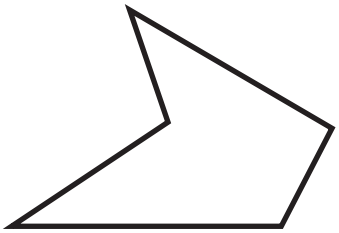

Circle the shape that is a regular polygon.

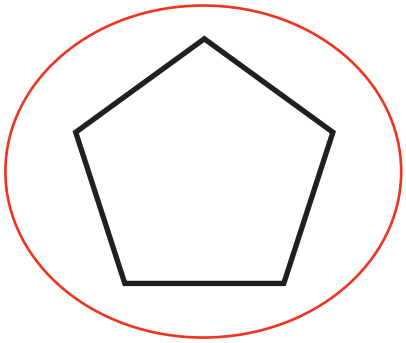

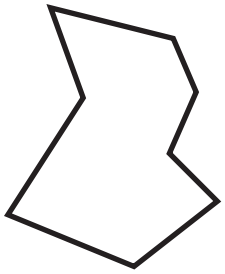

© ThuVienTiengAnh.Com