Patterns that Shrink

How many monkeys are on each bed if one jumps off every time?

Answers

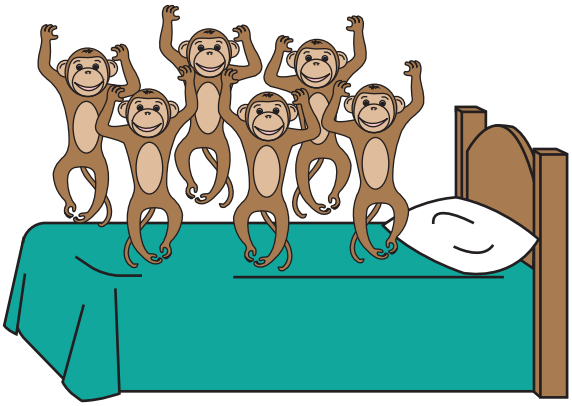

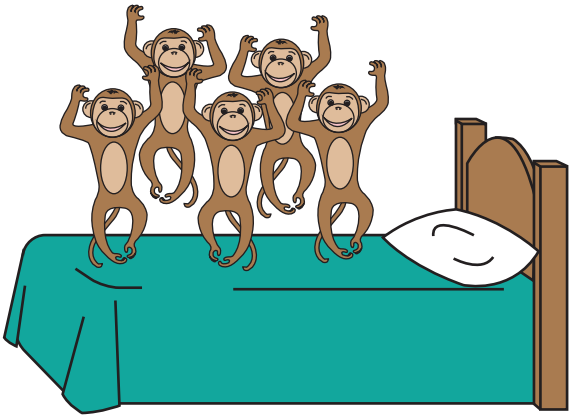

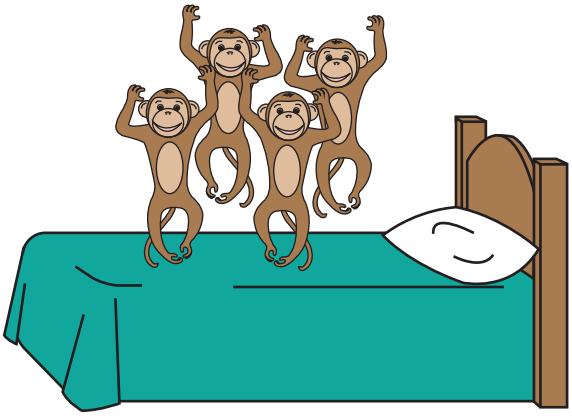

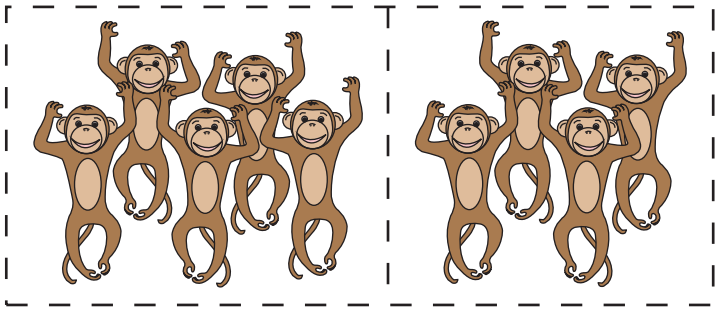

© ThuVienTiengAnh.Com

Patterns that Shrink

How many monkeys are on each bed if one jumps off every time?

Answers

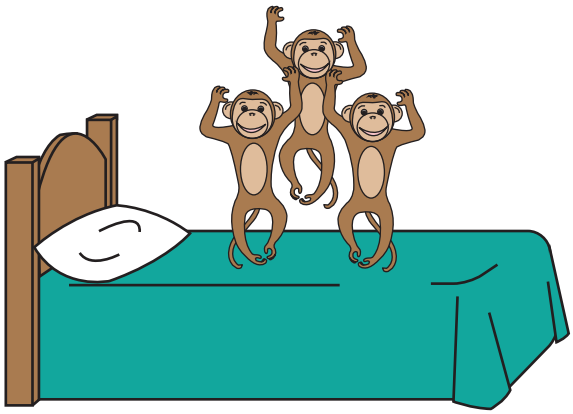

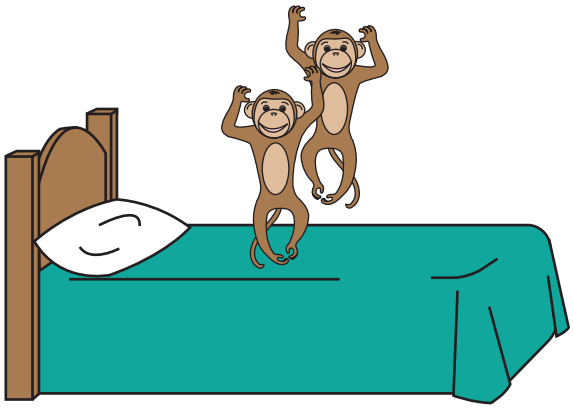

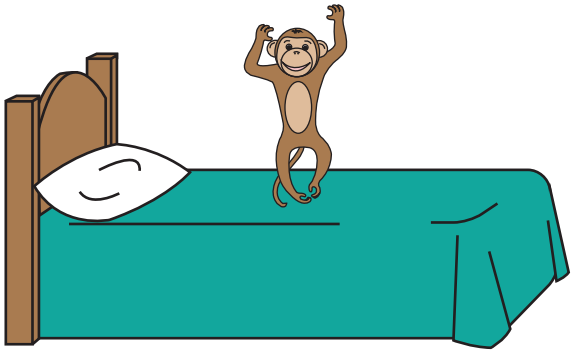

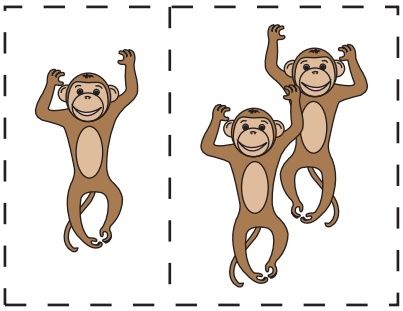

© ThuVienTiengAnh.Com