Name _____ Date _____

Learning the Concept of Zero Answers

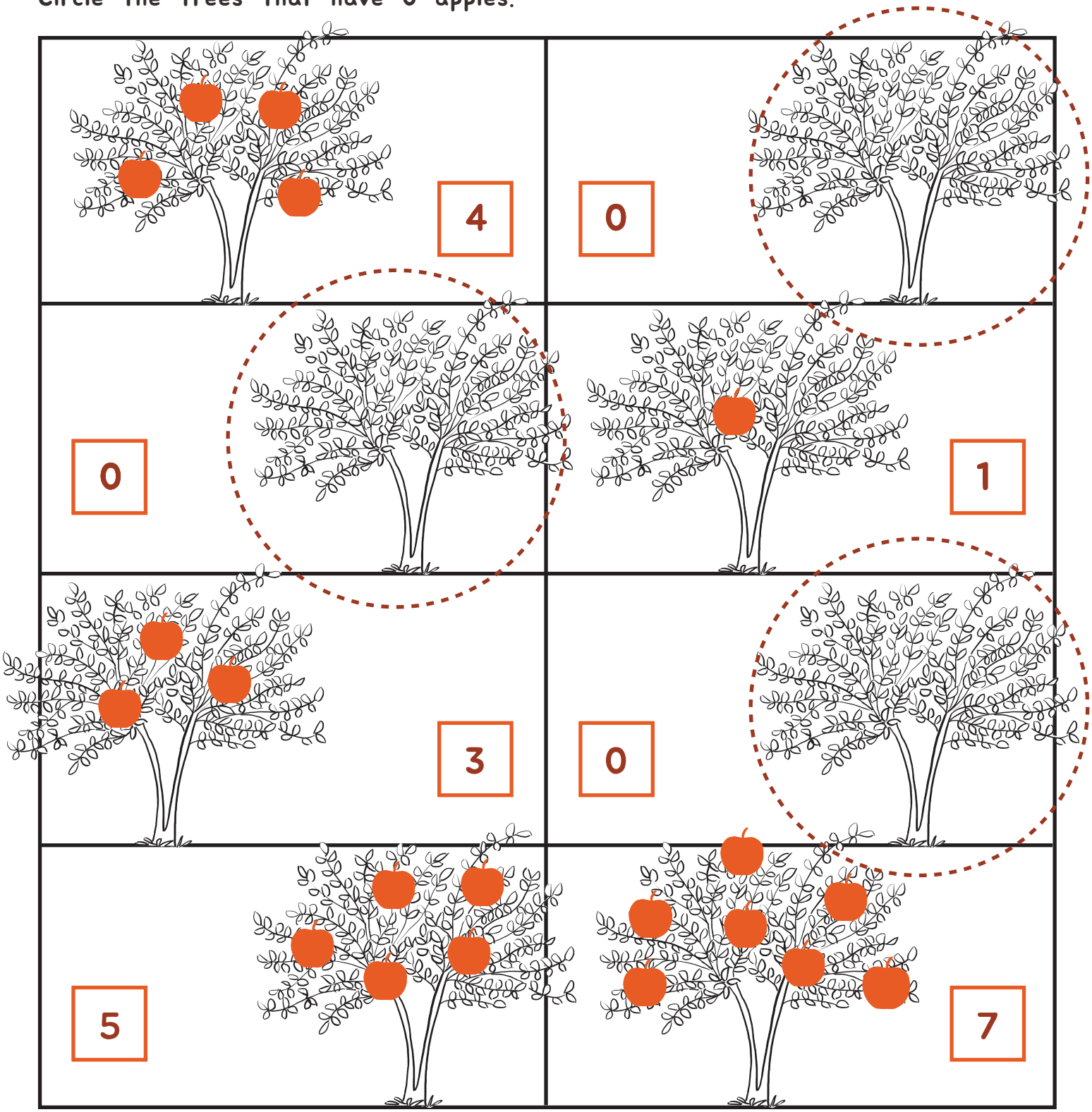

Directions: How many apples are on each tree? Write the number in the box. Circle the trees that have 0 apples.

© ThuVienTiengAnh.Com