NINJA ADDITION

answers

Hello! I'm Ninja Ken. Will you help me count up my throwing stars? It's easy! How many of each item do you see? Add them up and write the number in the box.

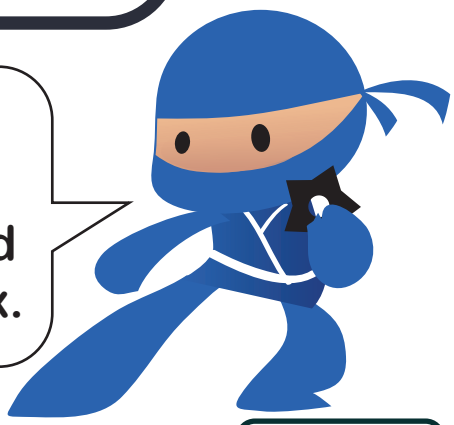

9 + 3 = 12

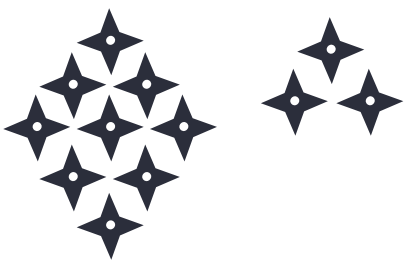

8 + 4 = 12

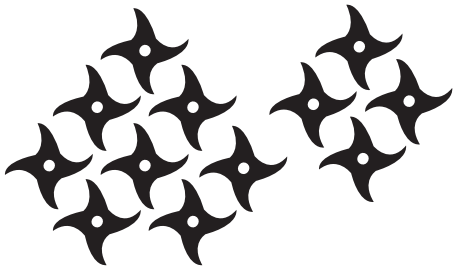

5 + 6 = 11

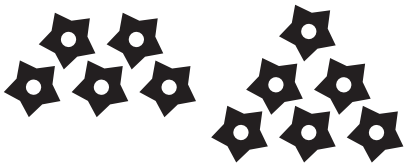

7 + 1 = 8

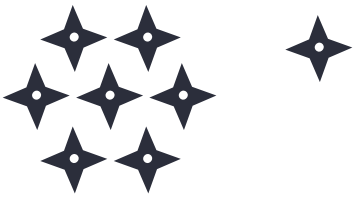

7 + 4 = 11

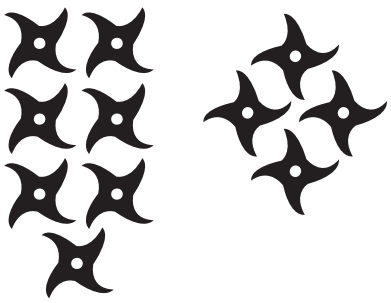

5 + 3 = 8

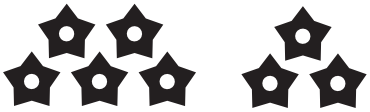

8 + 2 = 10

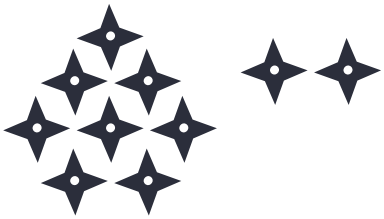

8 + 4 = 12

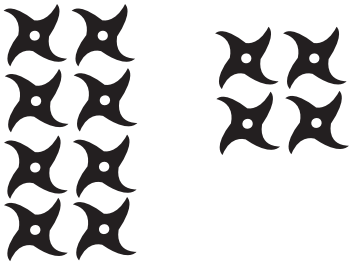

© ThuVienTiengAnh.Com