ANSWERS

Multiply Decimals with Models

Name: _____ Date: _____

Remember:
Multiplication is repeated addition, so we can add three equal groups of 0.6 to find the product.

Example: 3 x 0.6

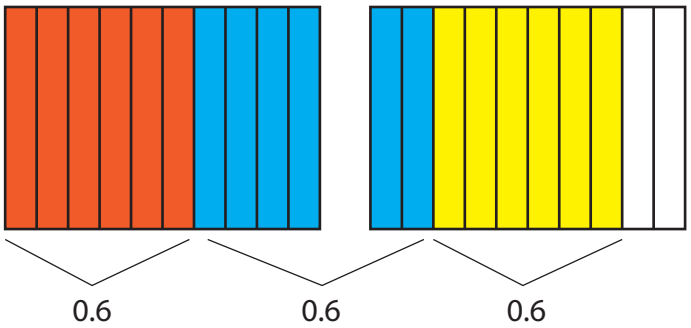

= 1.8

Directions: Color the models to solve.

4 x 0.7 = 2.8

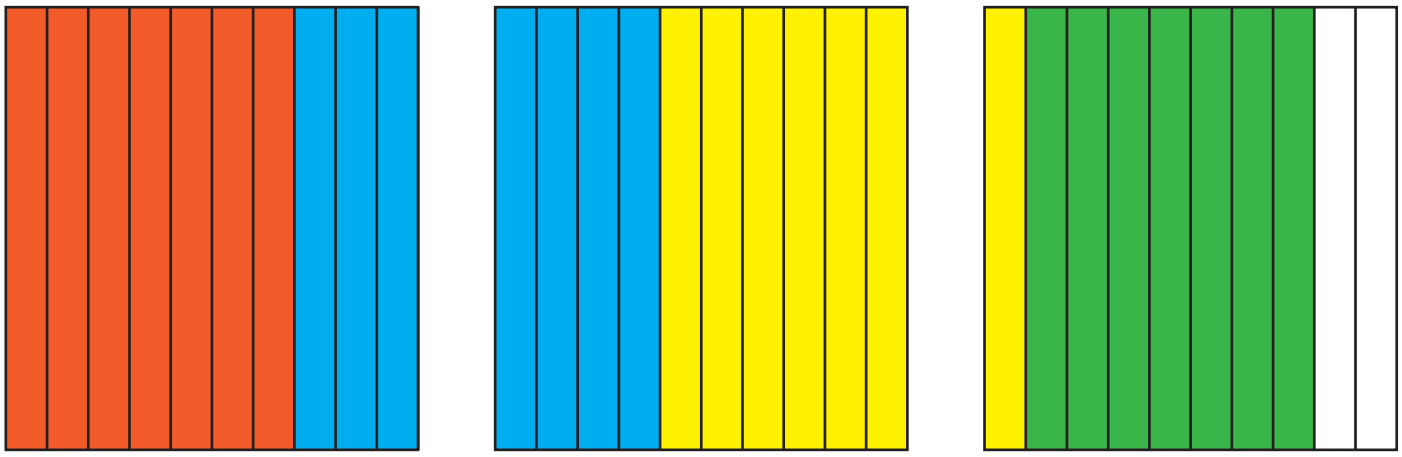

5 x 0.2 = 1.0

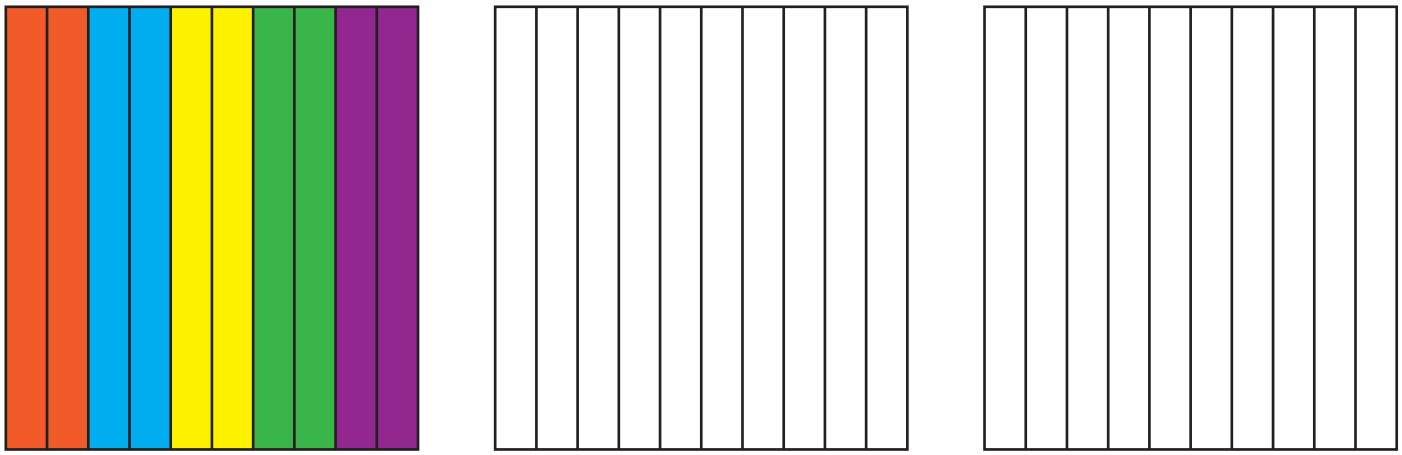

© ThuVienTiengAnh.Com

ANSWERS

Multiply Decimals with Models

Name: _____ Date: _____

3 x 0.8 = 2.4

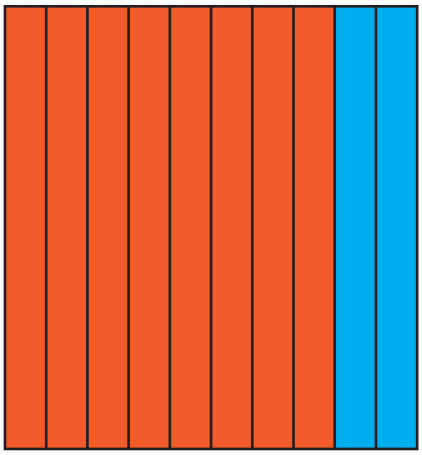

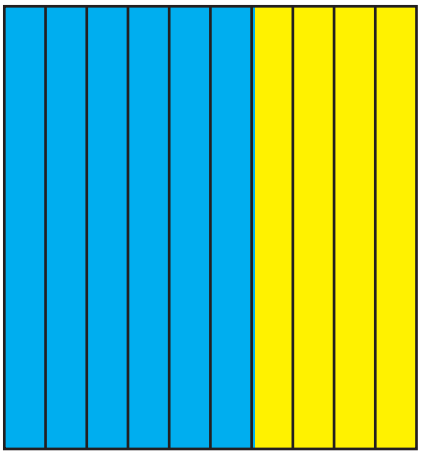

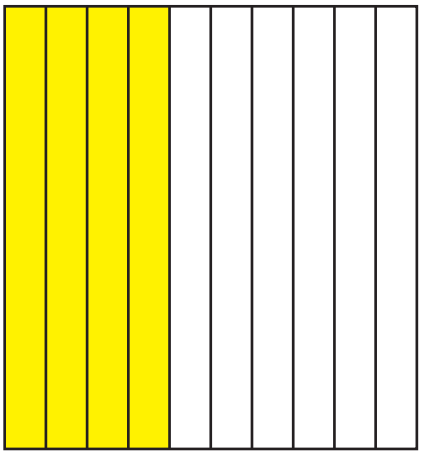

6 x 0.3 = 1.8

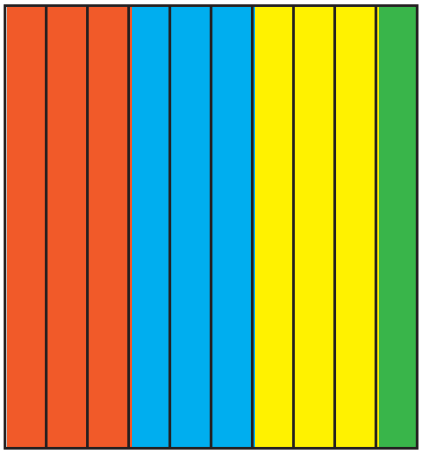

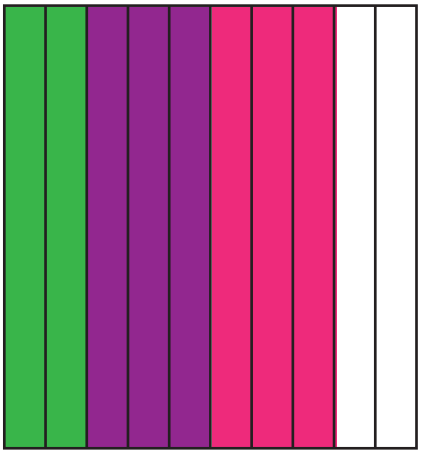

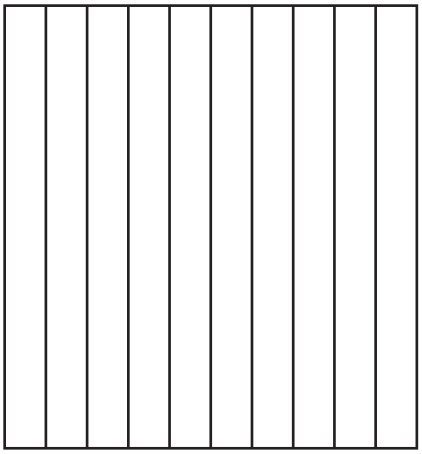

2 x 1.4 = 2.8

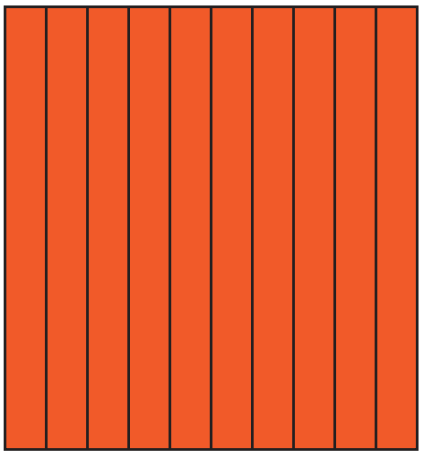

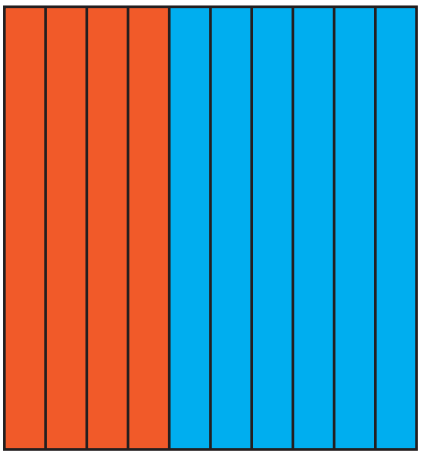

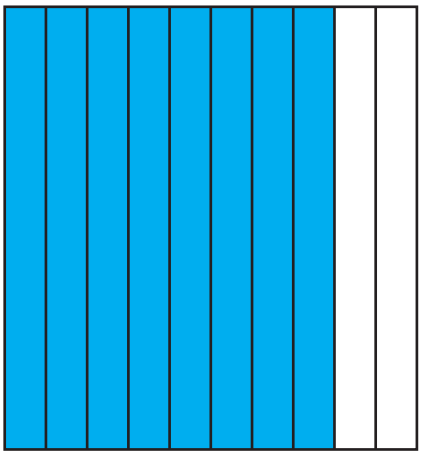

© ThuVienTiengAnh.Com