Name: _____ Date: _____

**Answer Sheet**

# Money & Place Value with Hundreds, Tens, and Ones

**Directions:** Look at the amounts on the left and fill in the place value chart. The first one is done for you.

| | Dollar Sign | Hundreds | Tens | Ones |
|---|---|---|---|---|
| 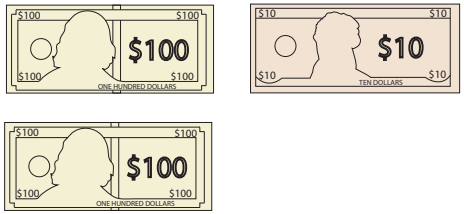 | $ | 2 | 1 | 0 |
| 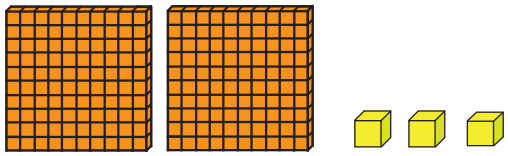 | $ | 2 | 0 | 3 |
| eight hundred and seventeen dollars | $ | 8 | 1 | 7 |
| $900 + $70 + $6 | $ | 9 | 7 | 6 |

© ThuVienTiengAnh.Com

# Money & Place Value with Hundreds, Tens, and Ones *Continued*

| | Dollar Sign | Hundreds | Tens | Ones |
|---|---|---|---|---|
| 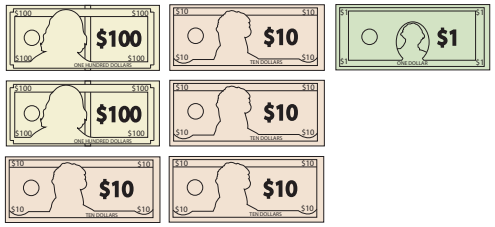 | $ | 2 | 4 | 1 |
| six hundred and forty-three dollars | $ | 6 | 4 | 3 |
| 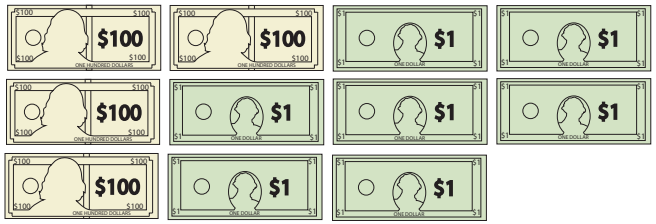 | $ | 4 | 0 | 7 |
| 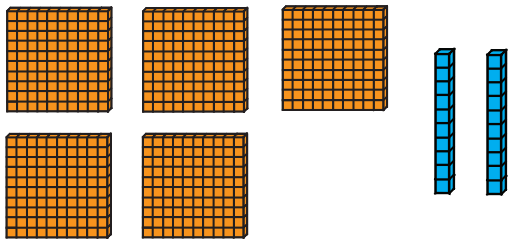 | $ | 5 | 2 | 0 |

© ThuVienTiengAnh.Com