Name _____ Date _____ Answer Key

Missing Numbers: 95-100

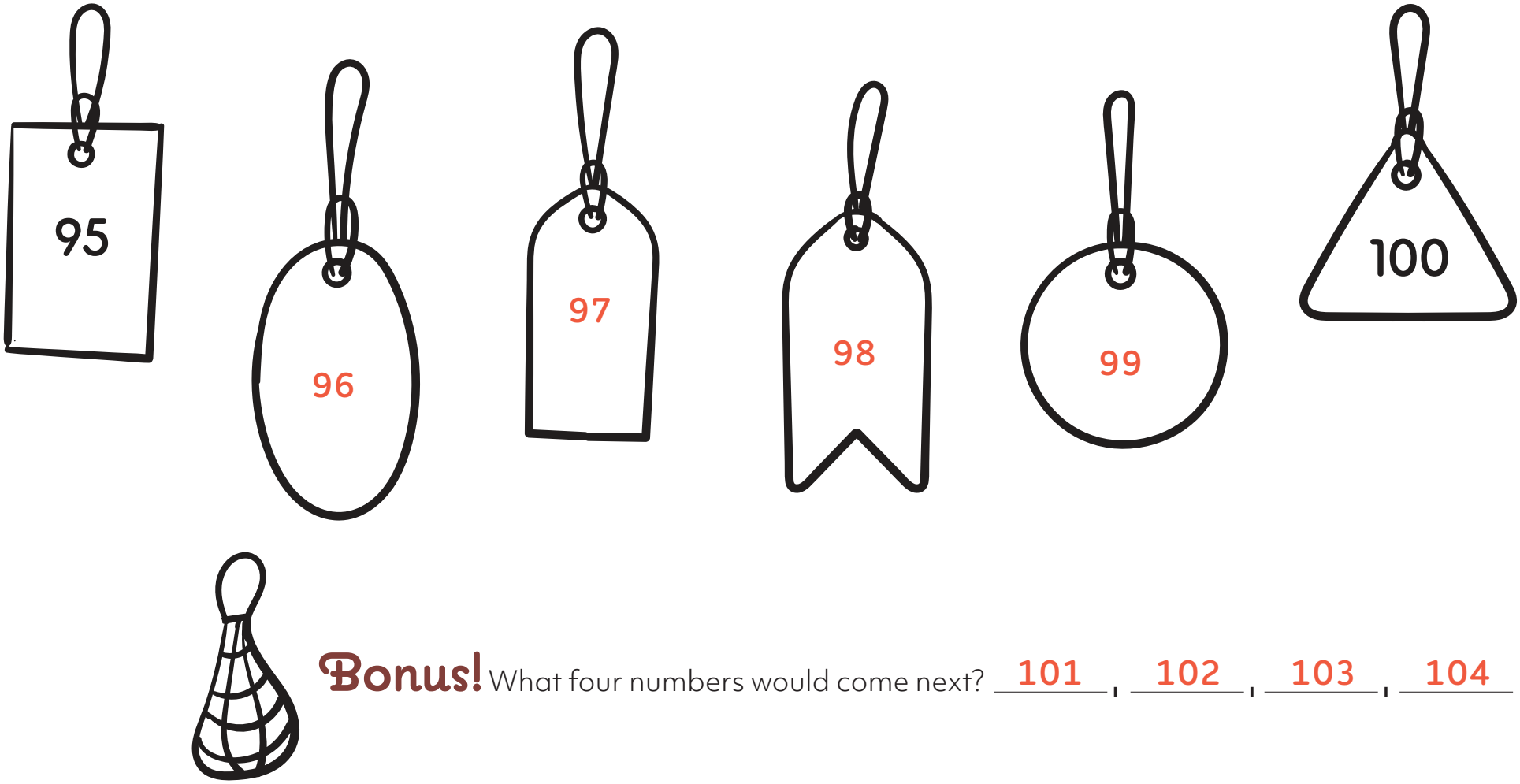

Fill in the missing numbers on the price tags.

Bonus! What four numbers would come next? 101, 102, 103, 104

© ThuVienTiengAnh.Com