Name _____ Date _____ Answer Key

Missing Numbers: 46–50

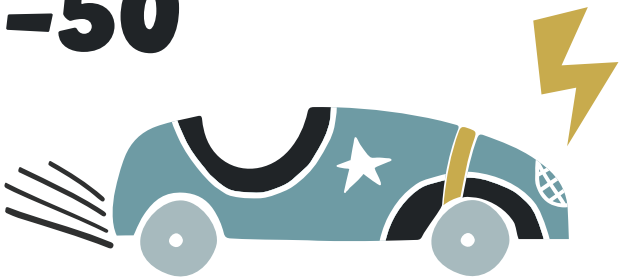

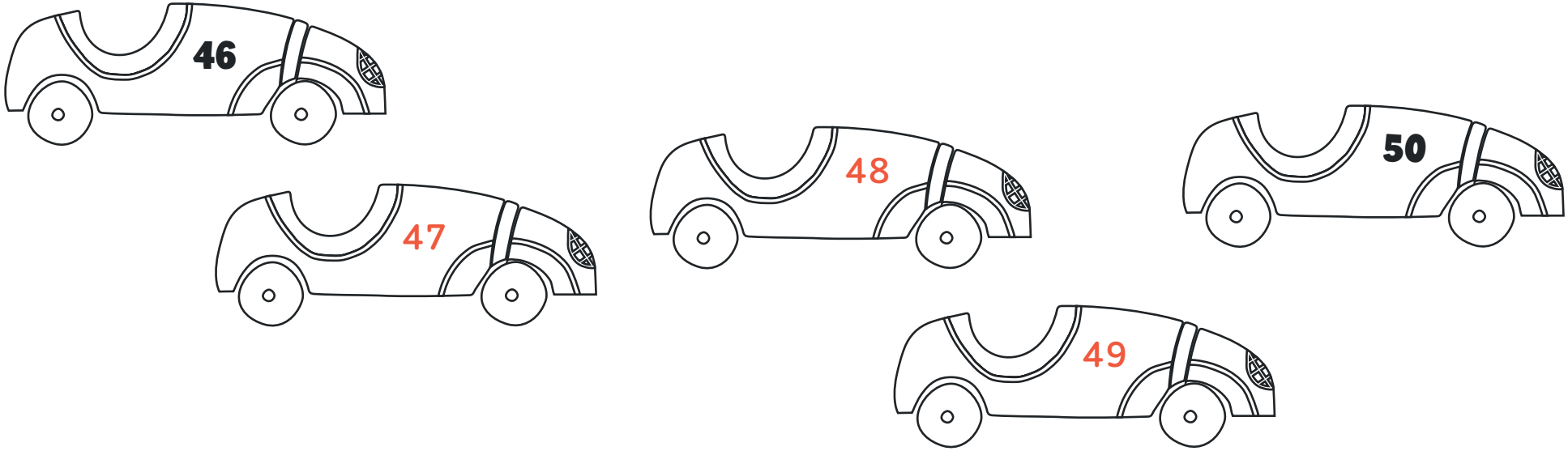

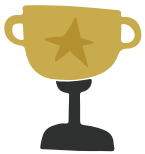

Fill in the missing numbers on the race cars.

Bonus! What four numbers would come next? 51 , 52 , 53 , 54

© ThuVienTiengAnh.Com