Name: _____ Date: _____

Answer Key

Mid-Year Kindergarten Math Assessment: Measurement

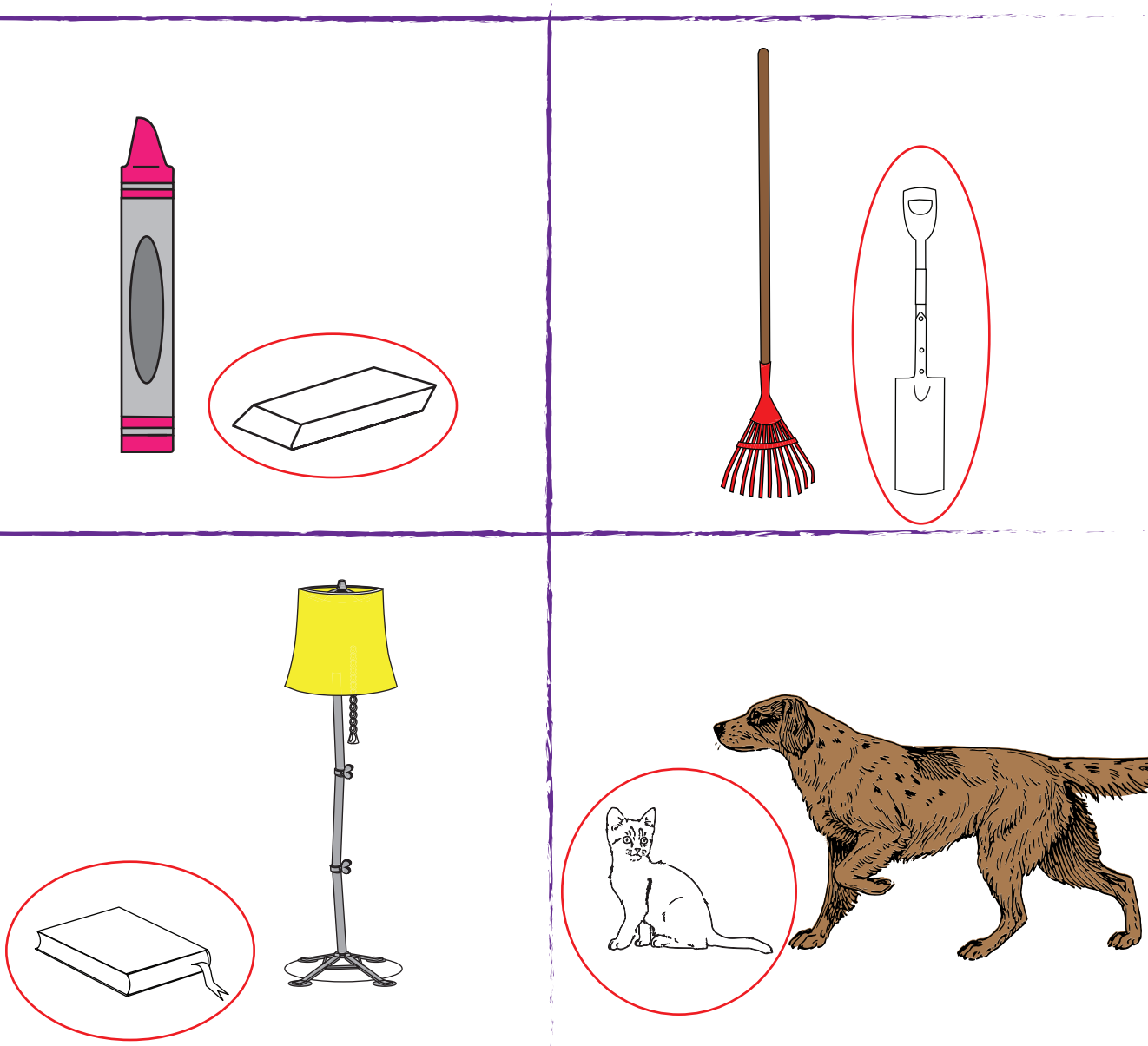

Directions: Circle the object in each pair that is shorter. Color the object in each pair that is longer.

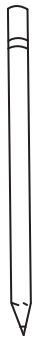

Draw something that is shorter than the pencil.

Answers will vary

© ThuVienTiengAnh.Com