ANSWERS

Measuring Fish

First estimate how many inches long you think each fish is from head to tail. Next go back to the top of the page and use your inch ruler to see how close your guesses are! Record your true measurements under each fish.

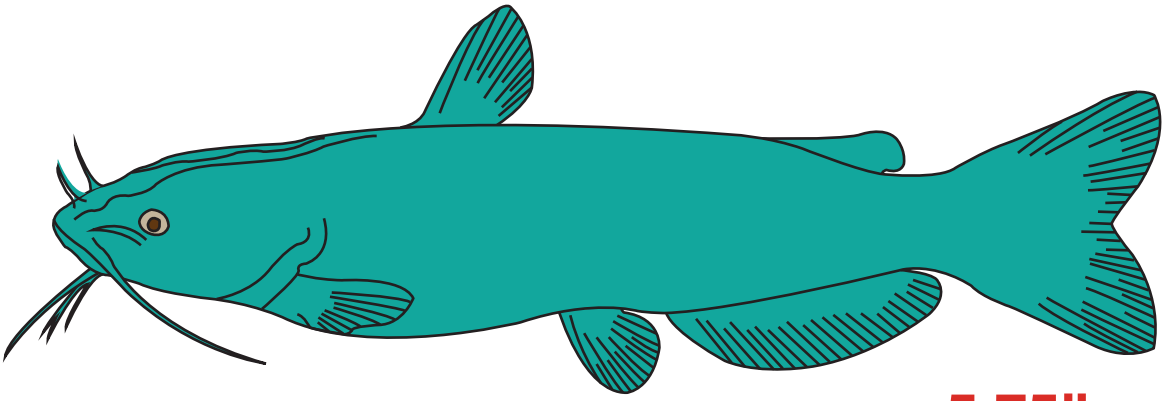

Estimated Length: _____ Actual Length: 5.75”

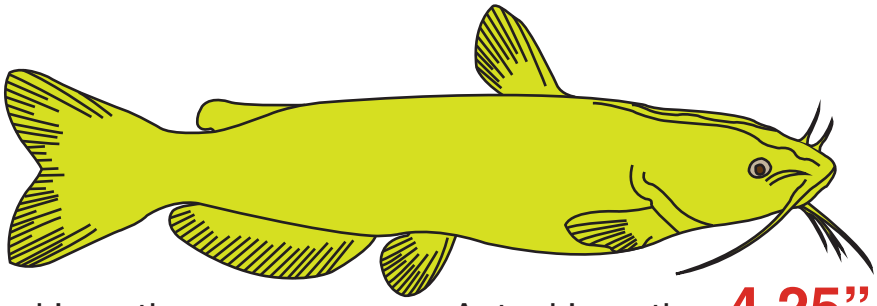

Estimated Length: _____ Actual Length: 4.25”

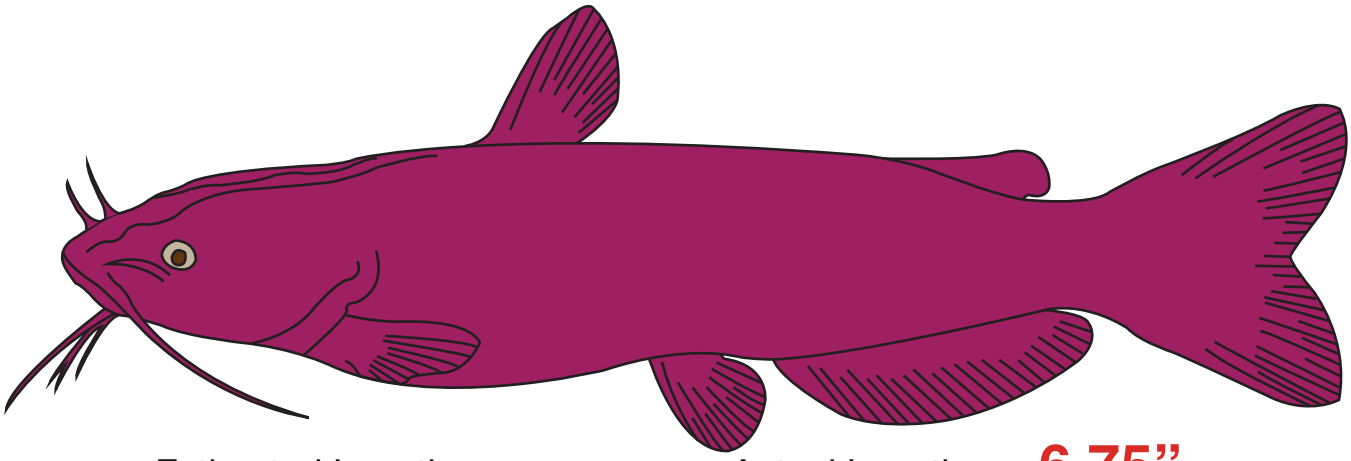

Estimated Length: _____ Actual Length: 6.75”

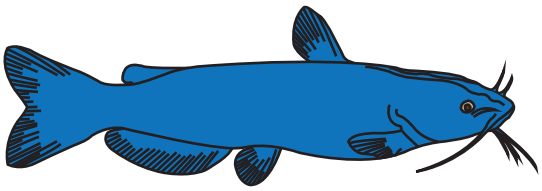

Estimated Length: _____ Actual Length: 2.75”

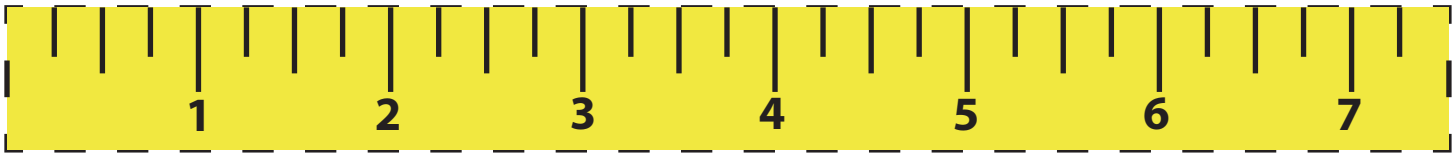

© ThuVienTiengAnh.Com