Name _____ Date _____

Measure the Fish!

Estimate the length of each fish. Then cut out the ruler to measure each fish in inches or centimeters.

Answer Key

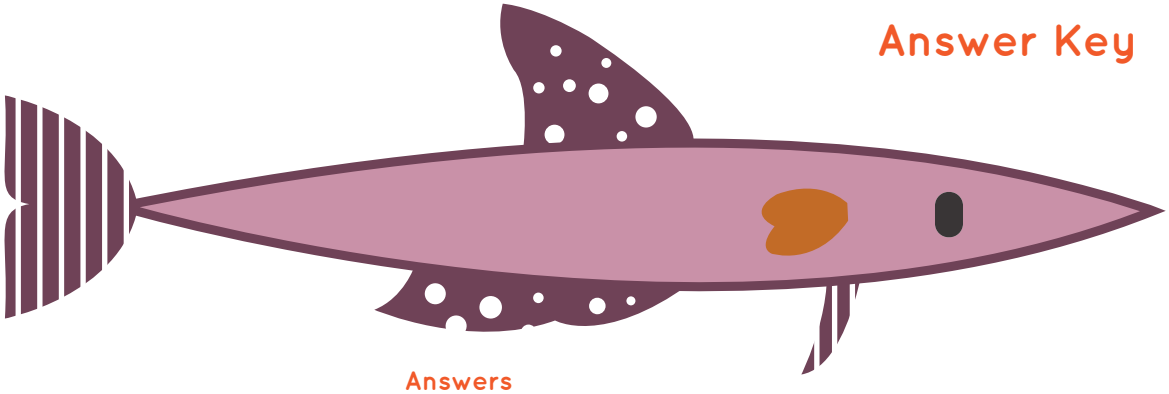

Estimated length in inches: Answers may vary. Length in inches: 6 in.

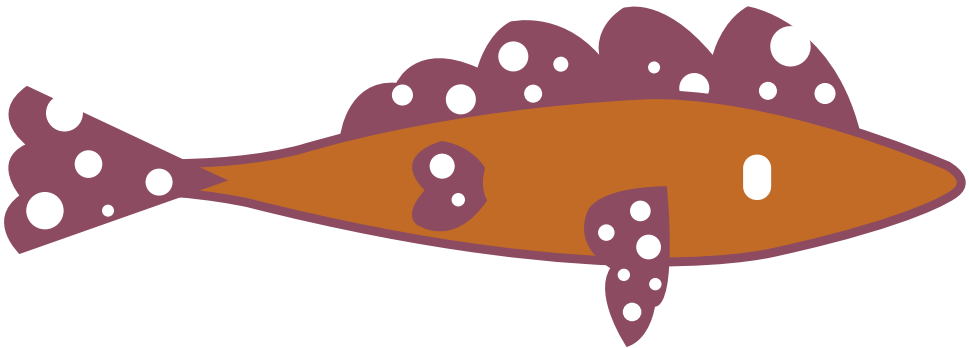

Estimated length in inches: Answers may vary. Length in inches: 5 in.

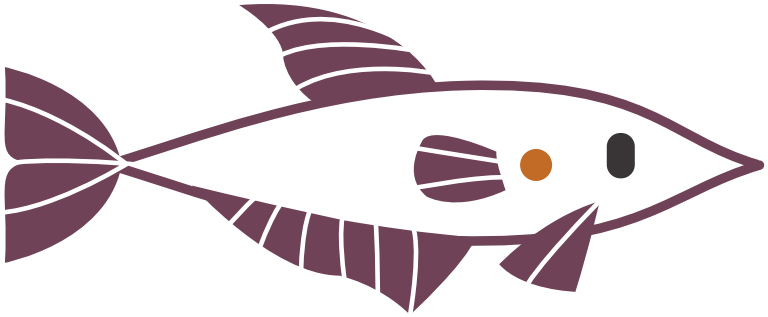

Estimated length in centimeters: Answers may vary. Length in centimeters: 10 cm.

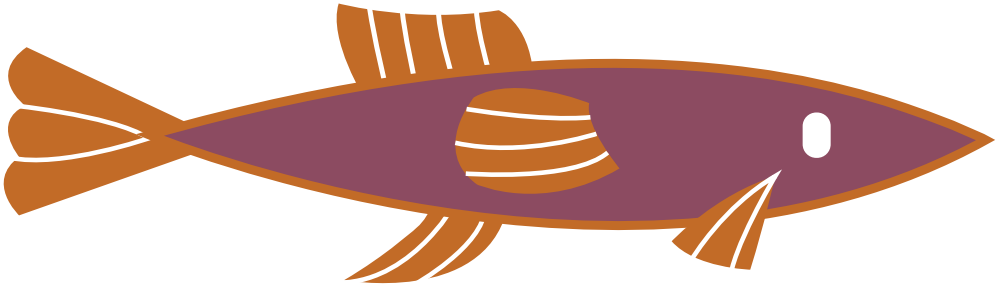

Estimated length in centimeters: Answers may vary. Length in centimeters: 13 cm.

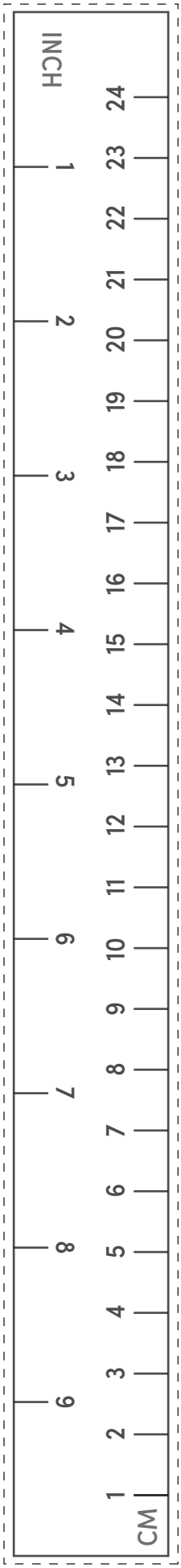

© ThuVienTiengAnh.Com