Name _____ Date _____

ANSWERS

Identifying Thirds

Write the correct fraction term that represents the shaded part of each shape: zero thirds, one third, two thirds, or three thirds.

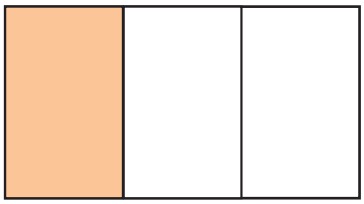

one third

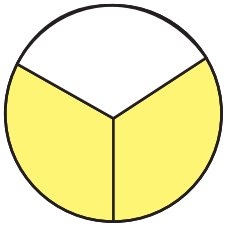

two thirds

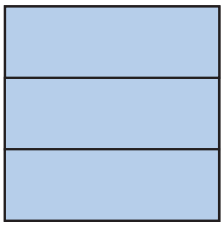

three thirds

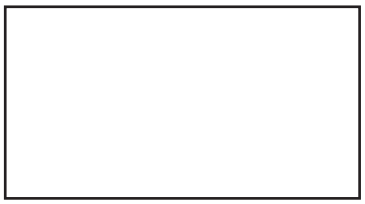

zero thirds

Write the correct fraction that represents the shaded part of each shape:

$\frac{0}{3}$, $\frac{1}{3}$, $\frac{2}{3}$ or $\frac{3}{3}$

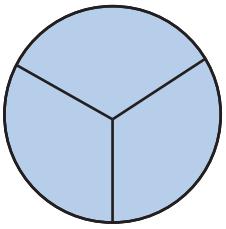

$\frac{3}{3}$

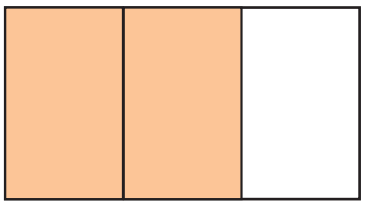

$\frac{2}{3}$

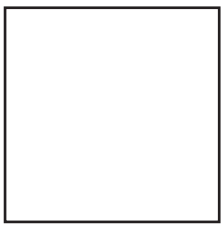

$\frac{0}{3}$

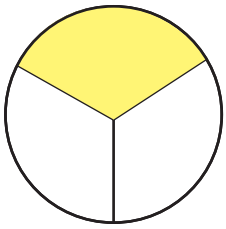

$\frac{1}{3}$

© ThuVienTiengAnh.Com