Name: Answer Key Date: _____

Identifying Shapes: Pentagons

Count the sides and write the name of each shape below.
Pentagons have 5 sides. Color all the pentagons **green**.

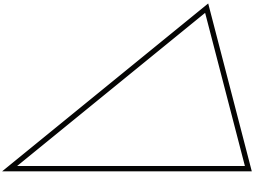

triangle

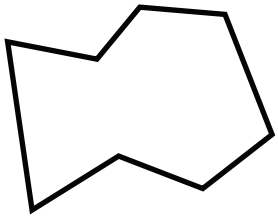

octagon

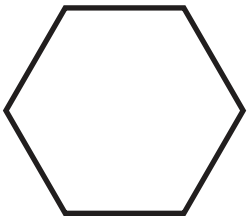

hexagon

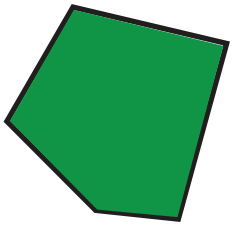

pentagon

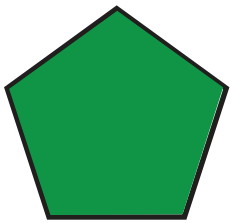

pentagon

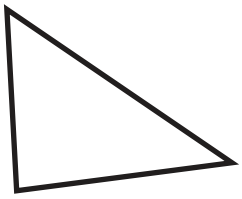

triangle

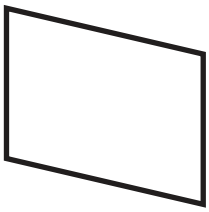

rhombus

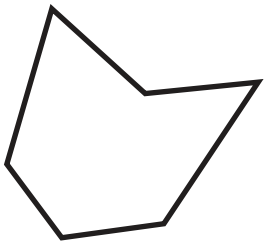

hexagon

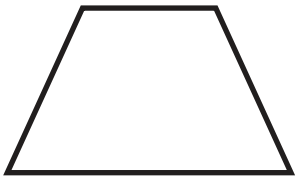

trapezoid

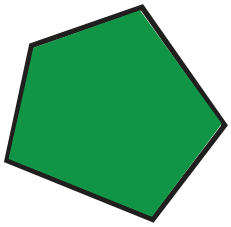

pentagon

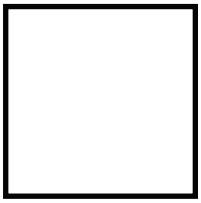

square

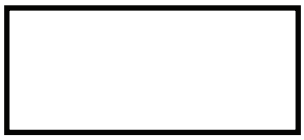

rectangle

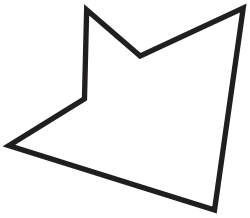

hexagon

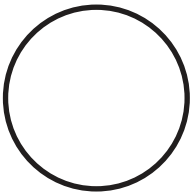

circle

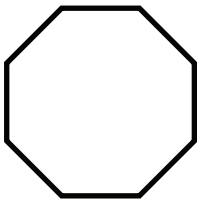

octagon

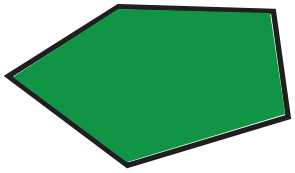

pentagon

© ThuVienTiengAnh.Com