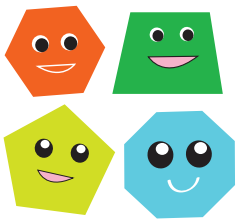

Polygons: Name That Shape

Use a ruler to draw a line to complete each shape. Do you know the name of the shape? Write it down on the line provided.

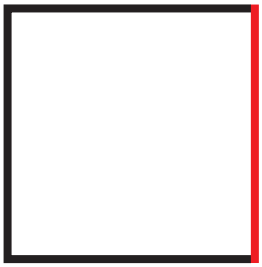

SQUARE

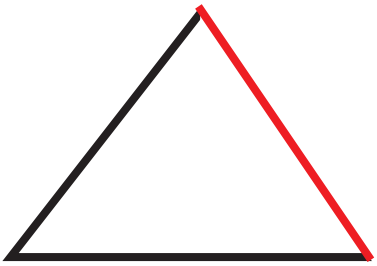

TRIANGLE

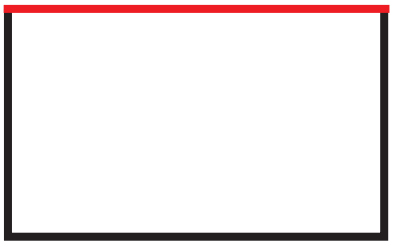

RECTANGLE

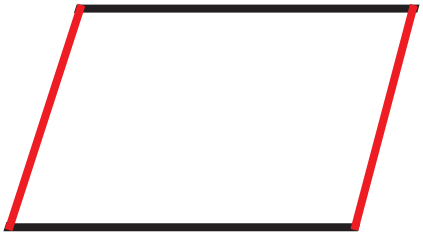

PARALLELOGRAM

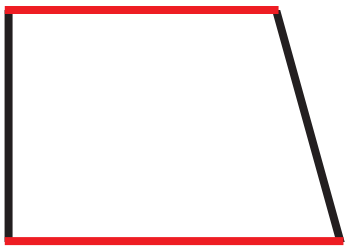

TRAPEZOID

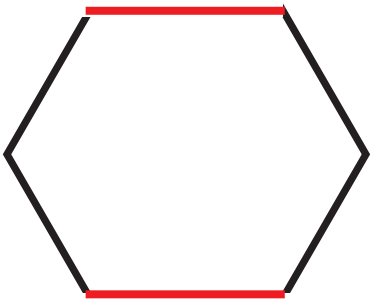

HEXAGON

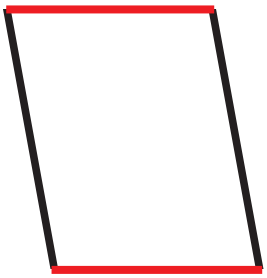

PARALLELOGRAM

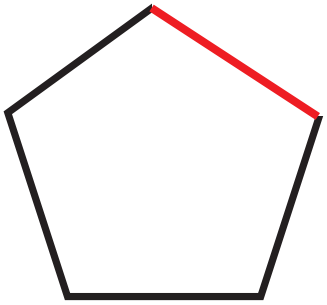

PENTAGON

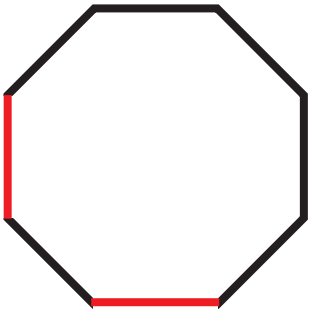

OCTAGON

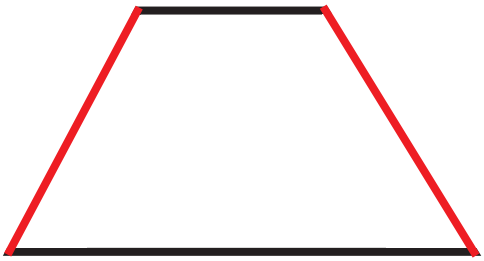

TRAPEZOID

© ThuVienTiengAnh.Com