Hidden Angles

Different angles are hidden in these pictures. Can you identify them?

Review:

- *A right angle is the 90 degree angle between two perpendicular lines.*
- *An acute angle is an angle less than 90 degrees but more than 0.*
- *An obtuse angle is an angle between 90 and 180 degrees.*

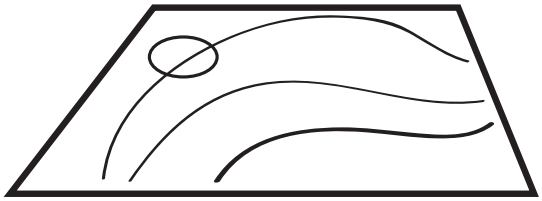

There are ___no___ right angles.
There are ___two___ acute angles.
There are ___two___ obtuse angles.

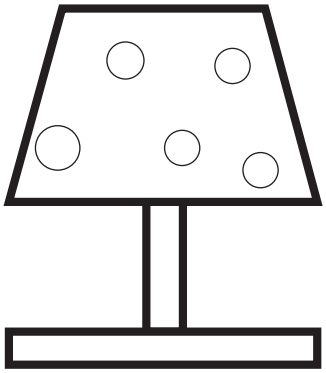

There are ___eight___ right angles.
There are ___two___ acute angles.
There are ___two___ obtuse angles.

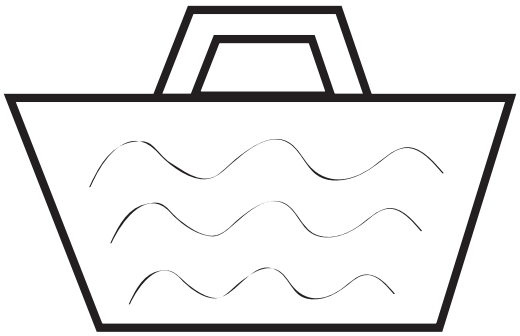

There are ___no___ right angles.
There are ___six___ acute angles.
There are ___six___ obtuse angles.

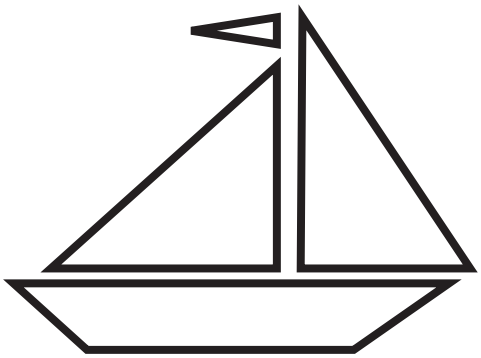

There are ___two___ right angles.
There are ___nine___ acute angles.
There are ___two___ obtuse angles.

© ThuVienTiengAnh.Com