How Many Noses?

Use the drawings to find out how many noses there are in each group of animals.

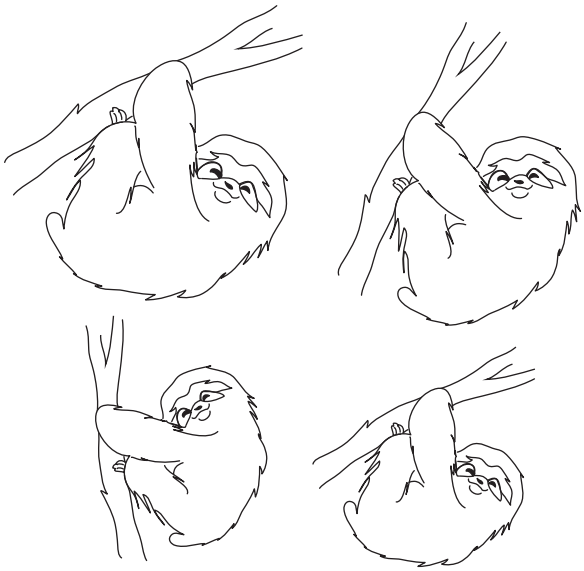

There are 4 noses.

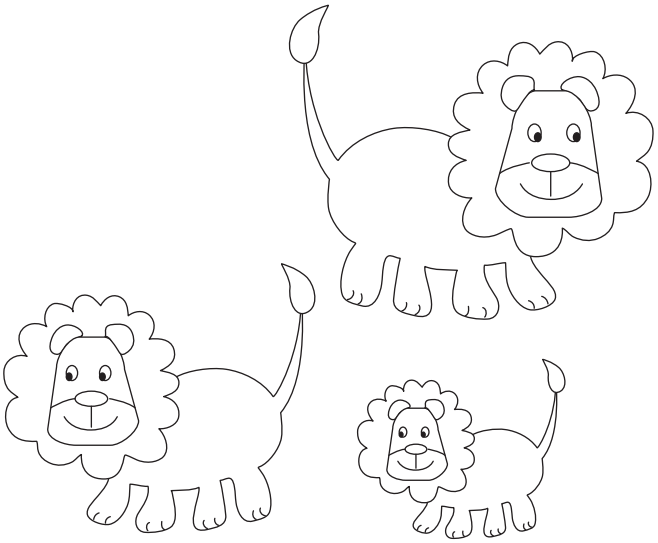

There are 3 noses.

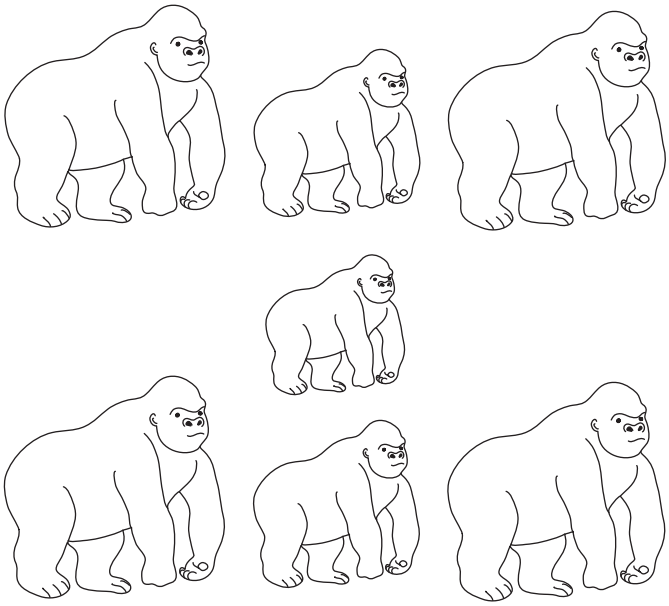

There are 7 noses.

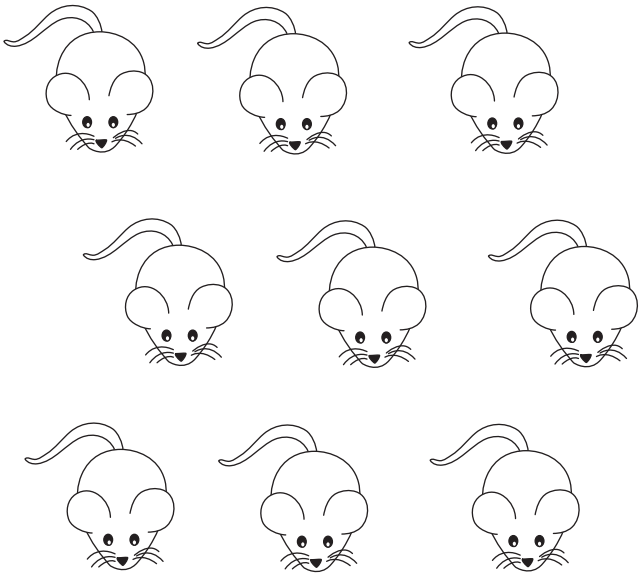

There are 9 noses.

© ThuVienTiengAnh.Com