How Many Feet?

Use the drawings to find out how many feet there are in each group of animals.

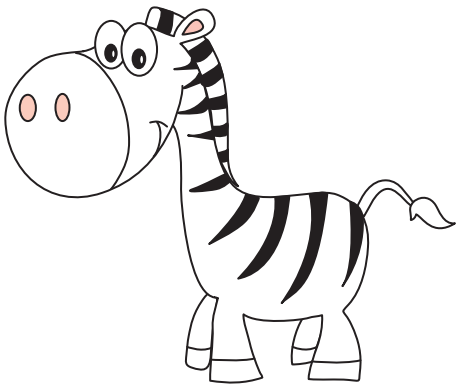

There are 4 feet.

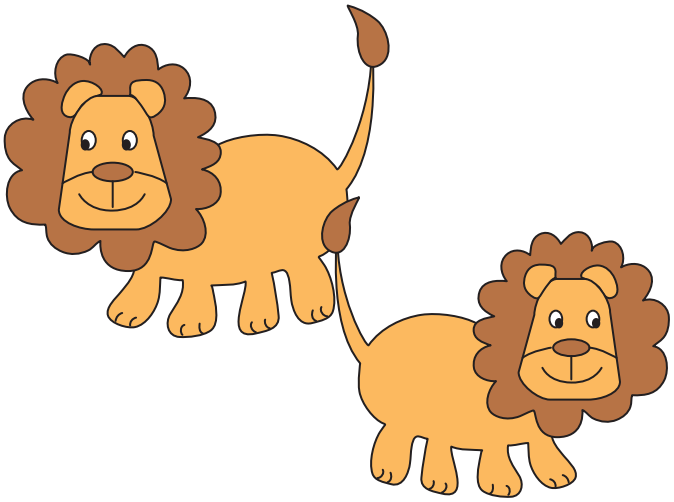

There are 8 feet.

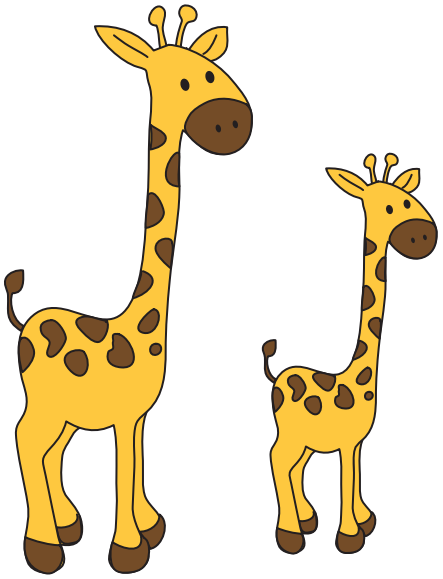

There are 8 feet.

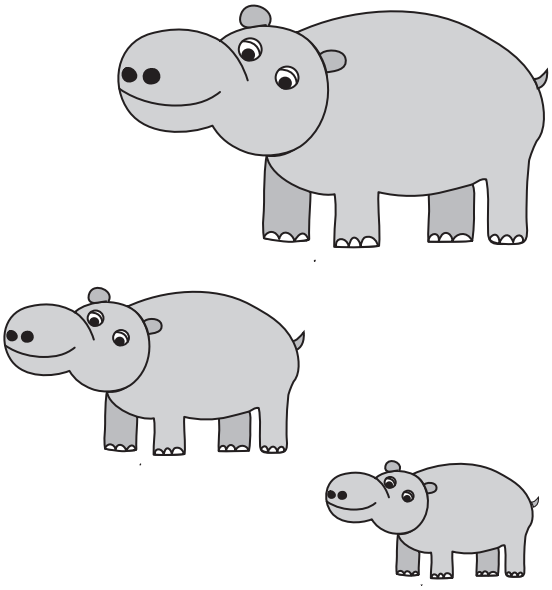

There are 12 feet.

© ThuVienTiengAnh.Com