How Many Ears?

Use the drawings to find out how many ears there are in each group of animals.

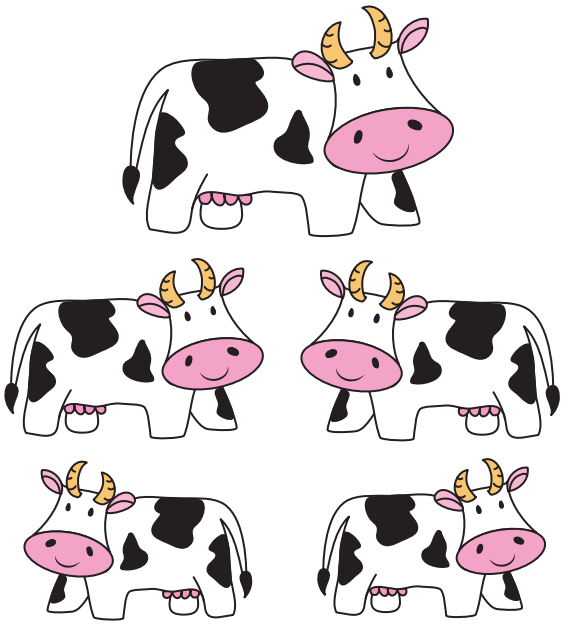

There are 10 ears.

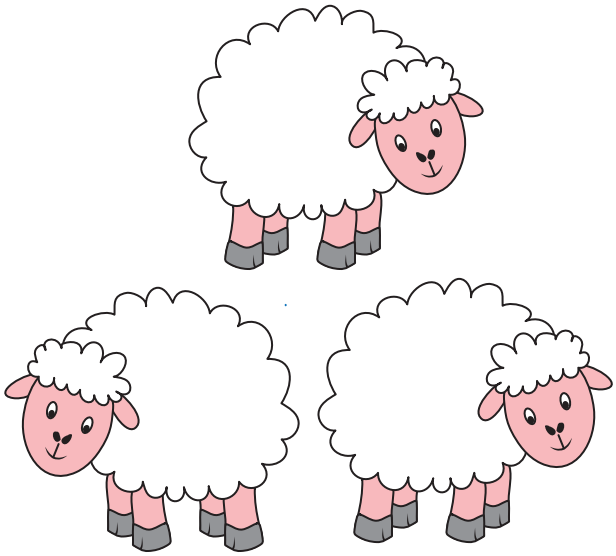

There are 6 ears.

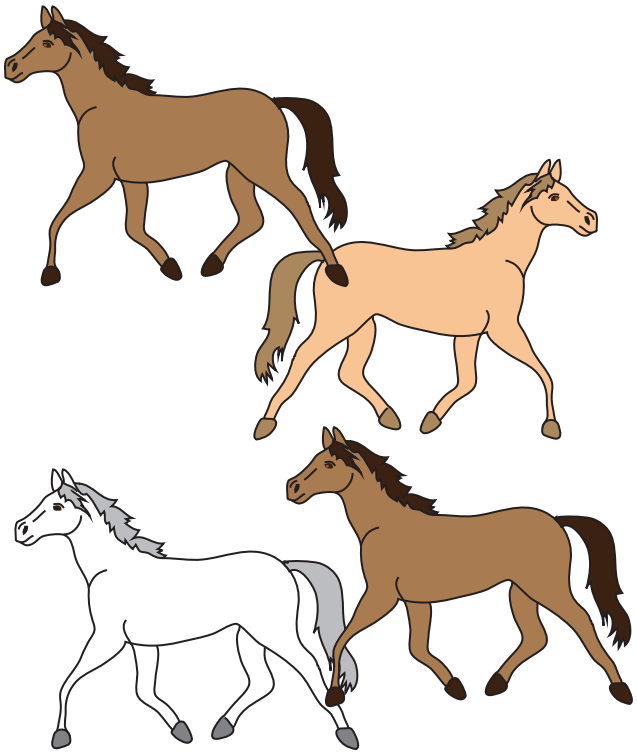

There are 8 ears.

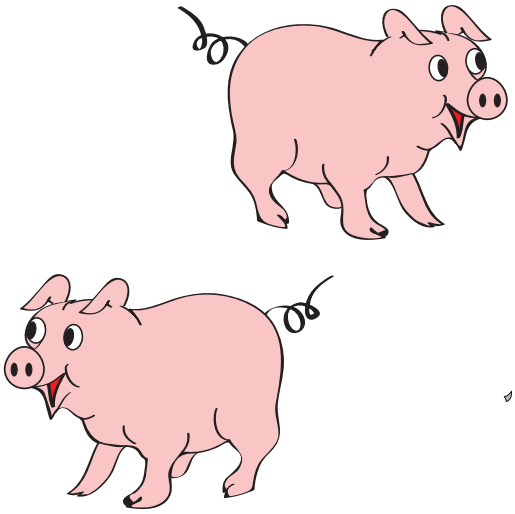

There are 4 ears.

© ThuVienTiengAnh.Com