ANSWERS

Hop to It!

Name: _____ Date: _____

Circle the largest number. Label the hundreds, tens, and ones on the other number. Add the three digit numbers, using a number line. Draw semi-circles to show each time you hop and add.

1.

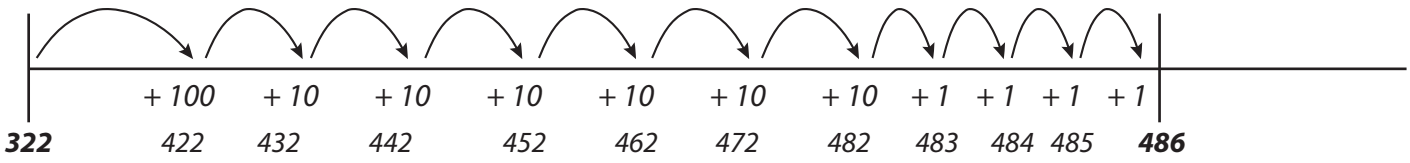

164 + 322

2.

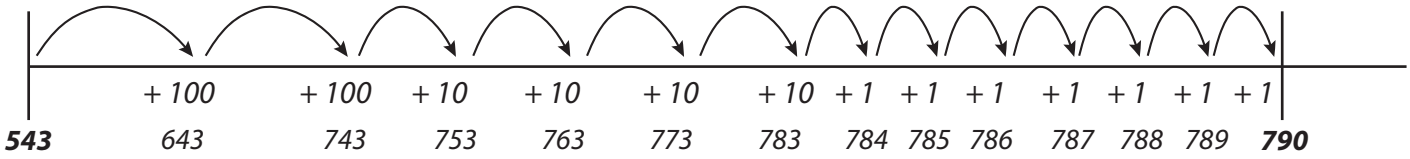

543 + 247

3.

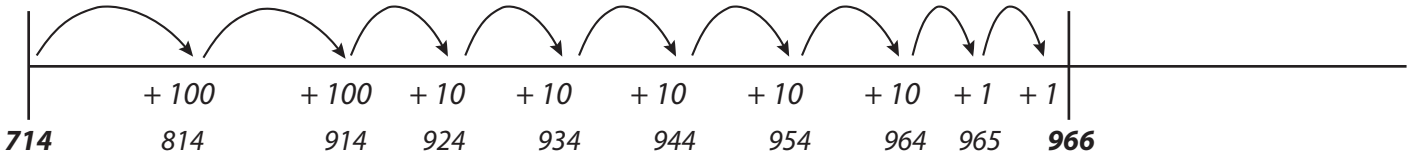

252 + 714

4.

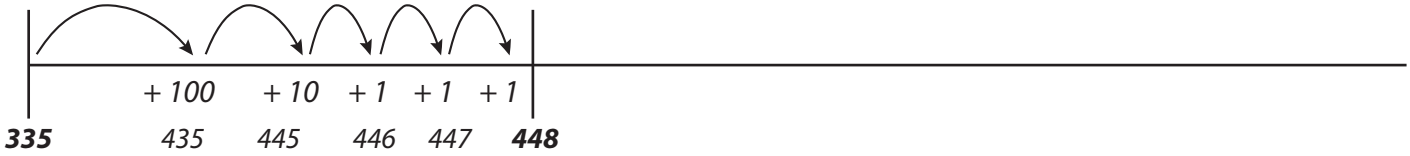

335 + 113

5.

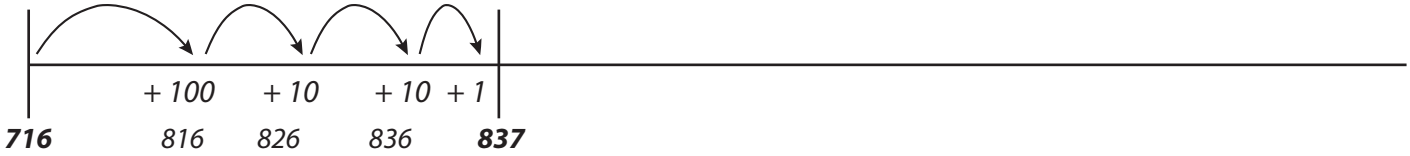

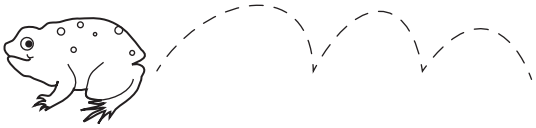

716 + 121

© ThuVienTiengAnh.Com