Name: _____ Date: _____

Answer Key

On the Half Hour:

Telling Time with Clockwork Cat

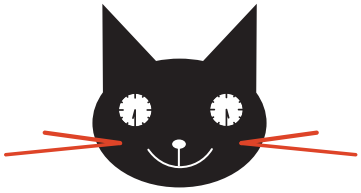

Directions: Write the time. The first problem has been done for you.

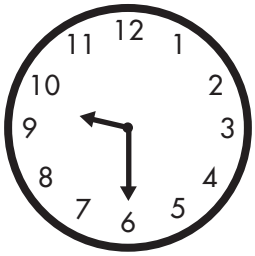

9:30

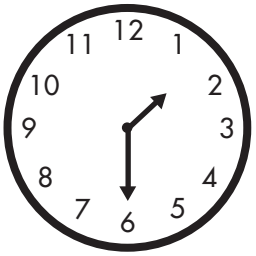

1:30

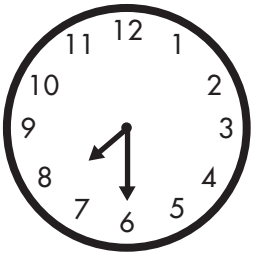

7:30

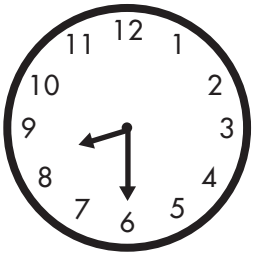

8:30

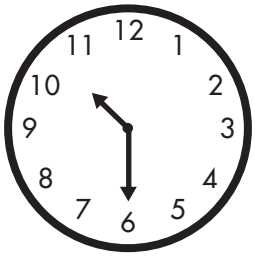

10:30

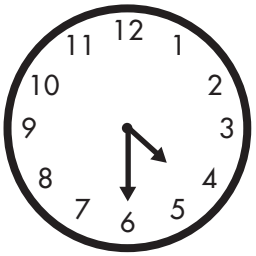

4:30

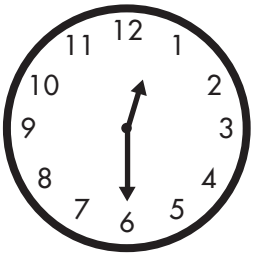

12:30

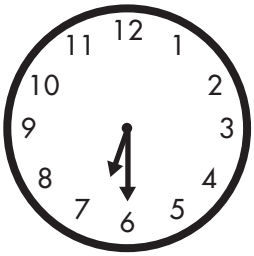

6:30

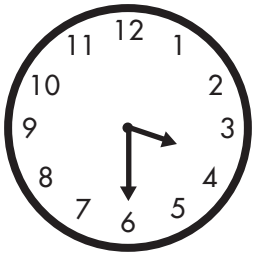

3:30

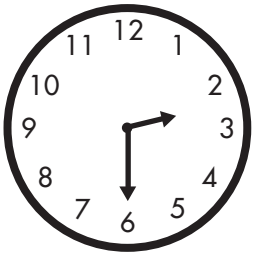

2:30

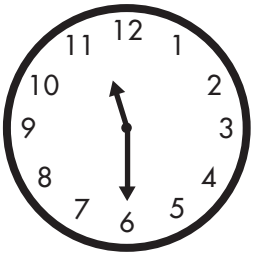

11:30

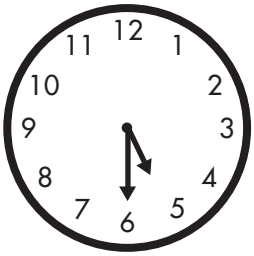

5:30

© ThuVienTiengAnh.Com