Geometry Review

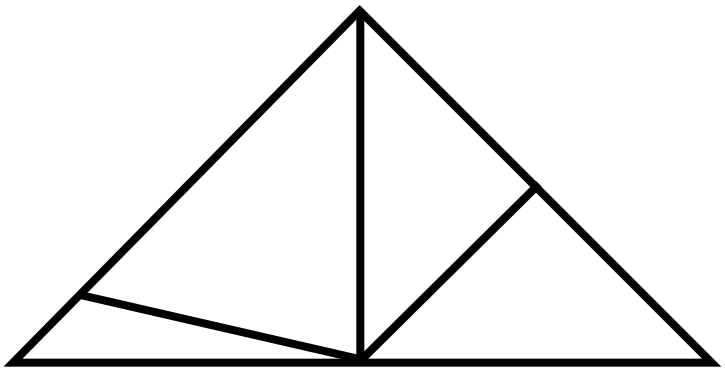

Use the picture below to answer the following questions.

1. How many right angles are there? 2
2. How many obtuse angles are there? 1
3. How many acute angles are there? 9
4. How many equilateral triangles are there? 0
5. How many isosceles triangles are there? 2
6. How many scalene triangles are there? 2

Name each polygon below on the lines provided.

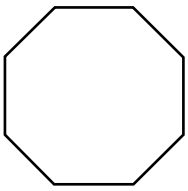

1. octogon

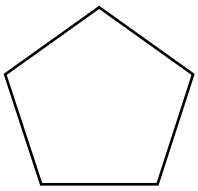

2. pentagon

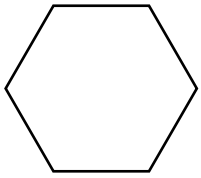

3. hexagon

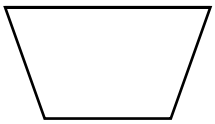

4. quadrilateral

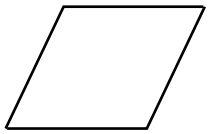

5. parallelogram

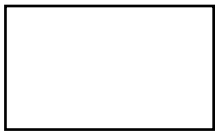

6. rectangle

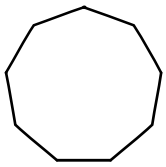

7. nonagon

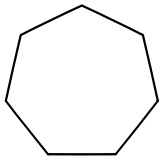

8. heptagon

© ThuVienTiengAnh.Com