# Geometry: Basic Lines Answers

Basic geometry uses **points**, **lines** and **angles**. The most common terms are defined below.

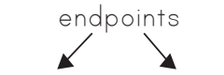

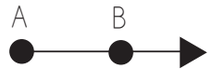

line segment AB
or $\overline{AB}$

**Line segments** have 2 endpoints.

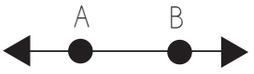

ray AB
or $\overrightarrow{AB}$

A **ray** only has 1 endpoint.

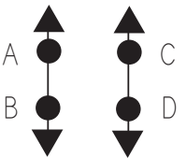

line AB
or $\overleftrightarrow{AB}$

A **line** has no ends.

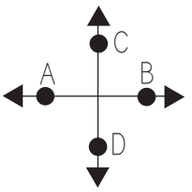

**parallel lines**
AB and CD
or $\overleftrightarrow{AB} \parallel \overleftrightarrow{CD}$

**perpendicular lines**
AB and CD
or $\overleftrightarrow{AB} \perp \overleftrightarrow{CD}$

Identify each line below.

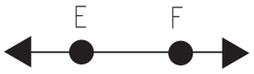


$\overleftrightarrow{EF}$

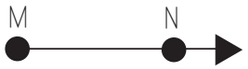


$\overrightarrow{MN}$

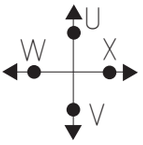


$\overleftrightarrow{UV} \perp \overleftrightarrow{WX}$

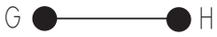


$\overline{GH}$

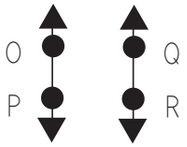


$\overleftrightarrow{OP} \parallel \overleftrightarrow{QR}$

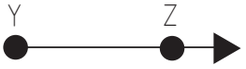


$\overrightarrow{YZ}$

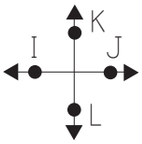


$\overleftrightarrow{IJ} \perp \overleftrightarrow{KL}$

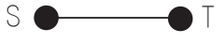


$\overline{ST}$

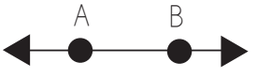


$\overleftrightarrow{AB}$

Draw each line below.

$\overline{AB}$

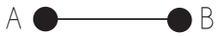


$\overleftrightarrow{KL} \perp \overleftrightarrow{MN}$

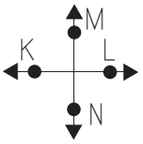


$\overrightarrow{CD}$

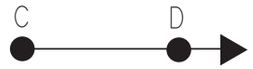


$\overrightarrow{OP}$

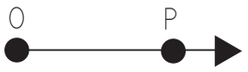


$\overleftrightarrow{EF}$

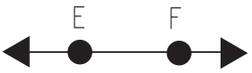


$\overleftrightarrow{QR} \parallel \overleftrightarrow{ST}$

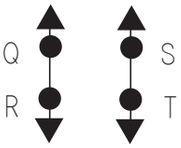


$\overleftrightarrow{GH} \parallel \overleftrightarrow{IJ}$

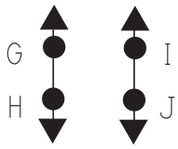


$\overline{UV}$

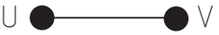


© ThuVienTiengAnh.Com