Name _____ Date _____ Answer Key

Understanding Fractions

What fraction of each shape has been shaded? Write the fraction under the shape. The first one has been done for you.

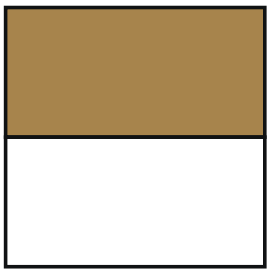

$\frac{1}{2}$

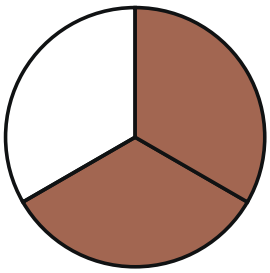

$\frac{2}{3}$

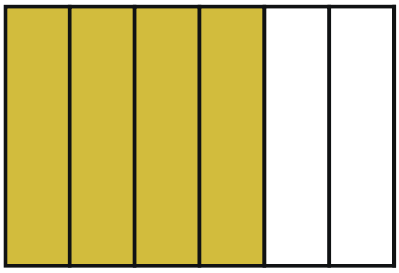

$\frac{4}{6}$

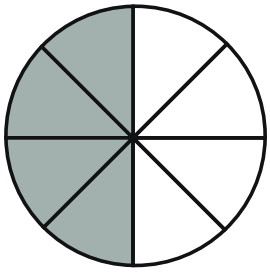

$\frac{4}{8}$

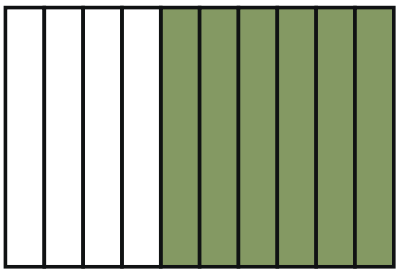

$\frac{6}{10}$

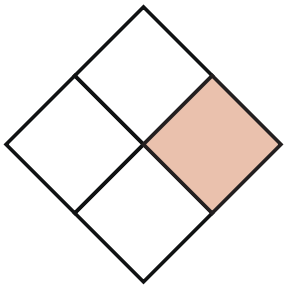

$\frac{1}{4}$

Shade each shape to show the given fraction. Placement of shading may vary.

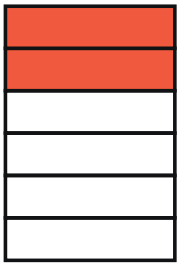

$\frac{2}{6}$

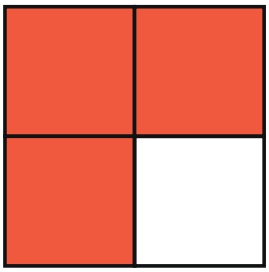

$\frac{3}{4}$

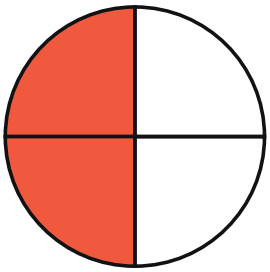

$\frac{2}{4}$

© ThuVienTiengAnh.Com