Fraction Practice

Write the correct fraction on the lines below.

1. 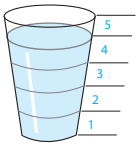

The glass is about __4__/__5__ full of water.

2. 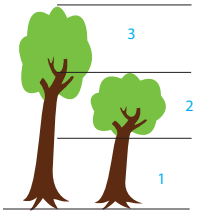

The small tree is only __2__/__3__ the size of the big tree.

3. 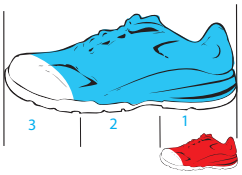

The baby's shoe is __1__/__3__ the length of the big shoe.

4. 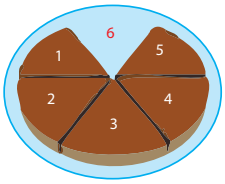

There is __5__/__6__of the pie left.

5. 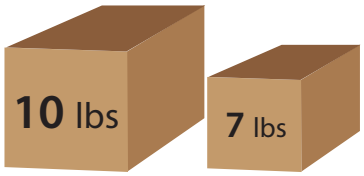

The small box's weight is only __7__/__10__ of the big box's weight.

6. 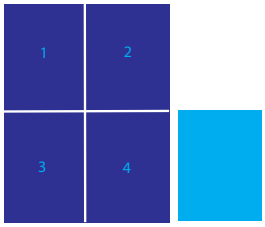

The size of the small rectangle is __1__/__3__ the size of the big rectangle.

© ThuVienTiengAnh.Com