Fish Bowl

ANSWERS

Count the goldfish in each bowl. Write the number in the box. Write < or > to show which bowl has more fish.

< means **less than**
> means **greater than**

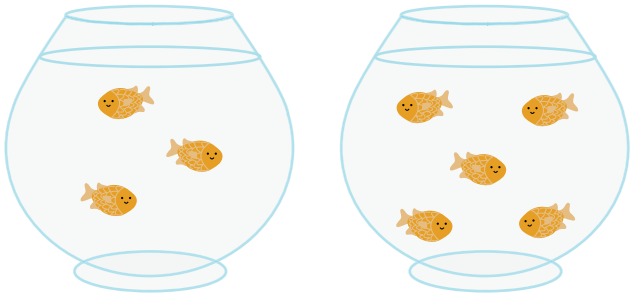

3 < 5

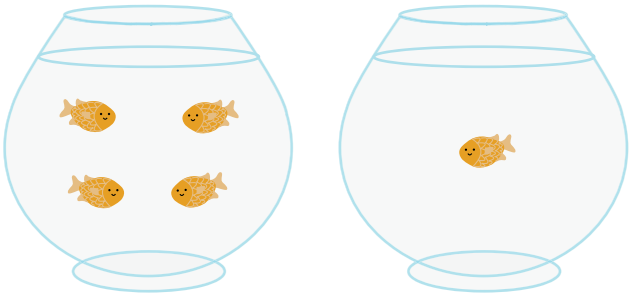

4 > 1

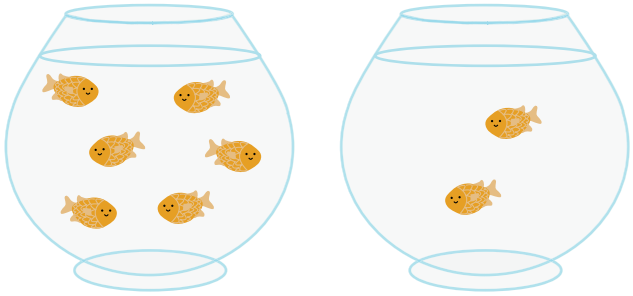

6 > 2

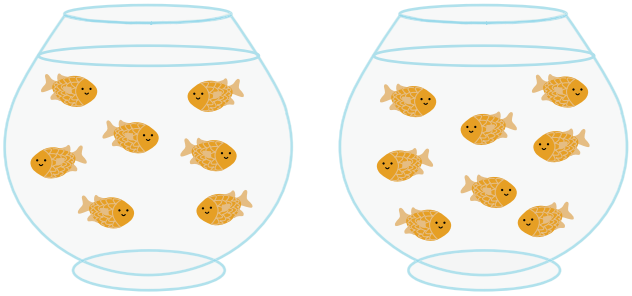

7 < 8

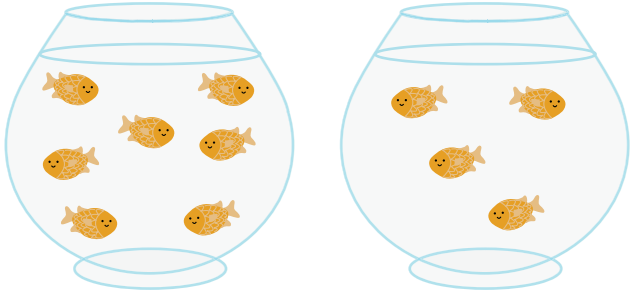

7 > 4

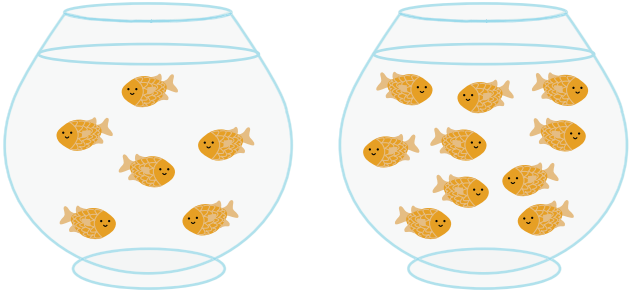

6 < 10

© ThuVienTiengAnh.Com