Name: _____ Date: _____

ANSWERS

Finding Hexagons

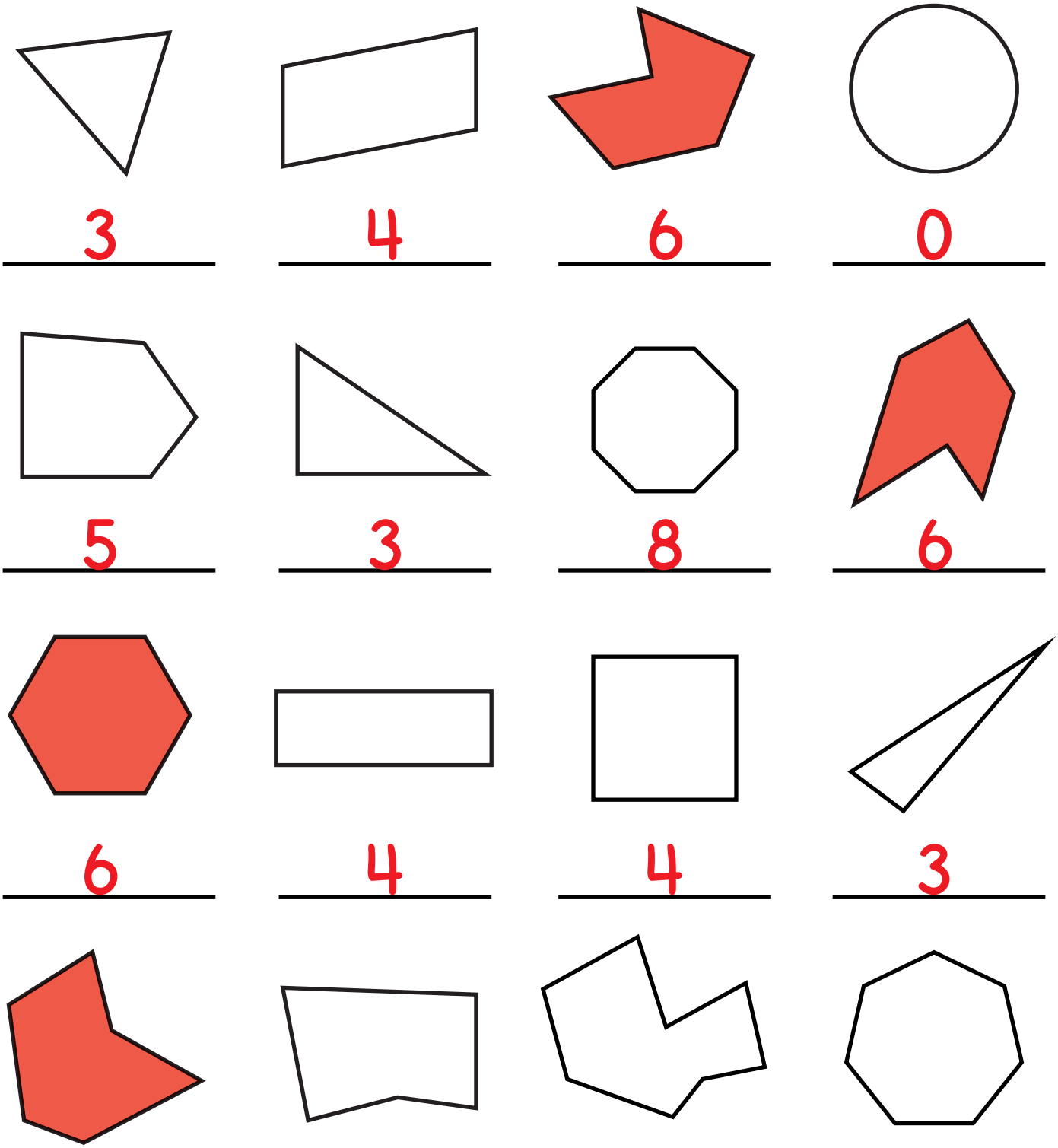

Write the number of sides under each shape. Then color all the hexagons **red**.

3 | 4 | 6 | 0

5 | 3 | 8 | 6

6 | 4 | 4 | 3

6 | 5 | 8 | 7

© ThuVienTiengAnh.Com