Name _____ Date _____

Answers Counting Practice: 1-10

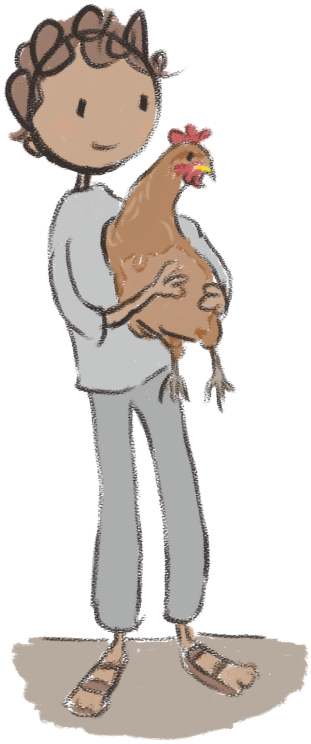

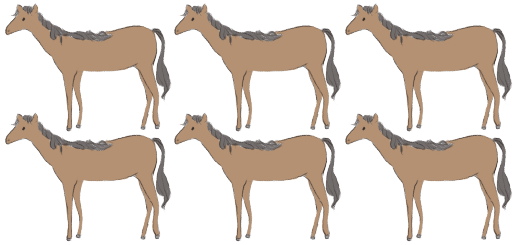

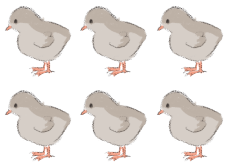

How many horses do you see? How many chicks do you see?
Count them out loud.

The number of 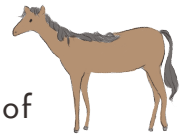 is **the same** as the number of 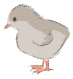 .

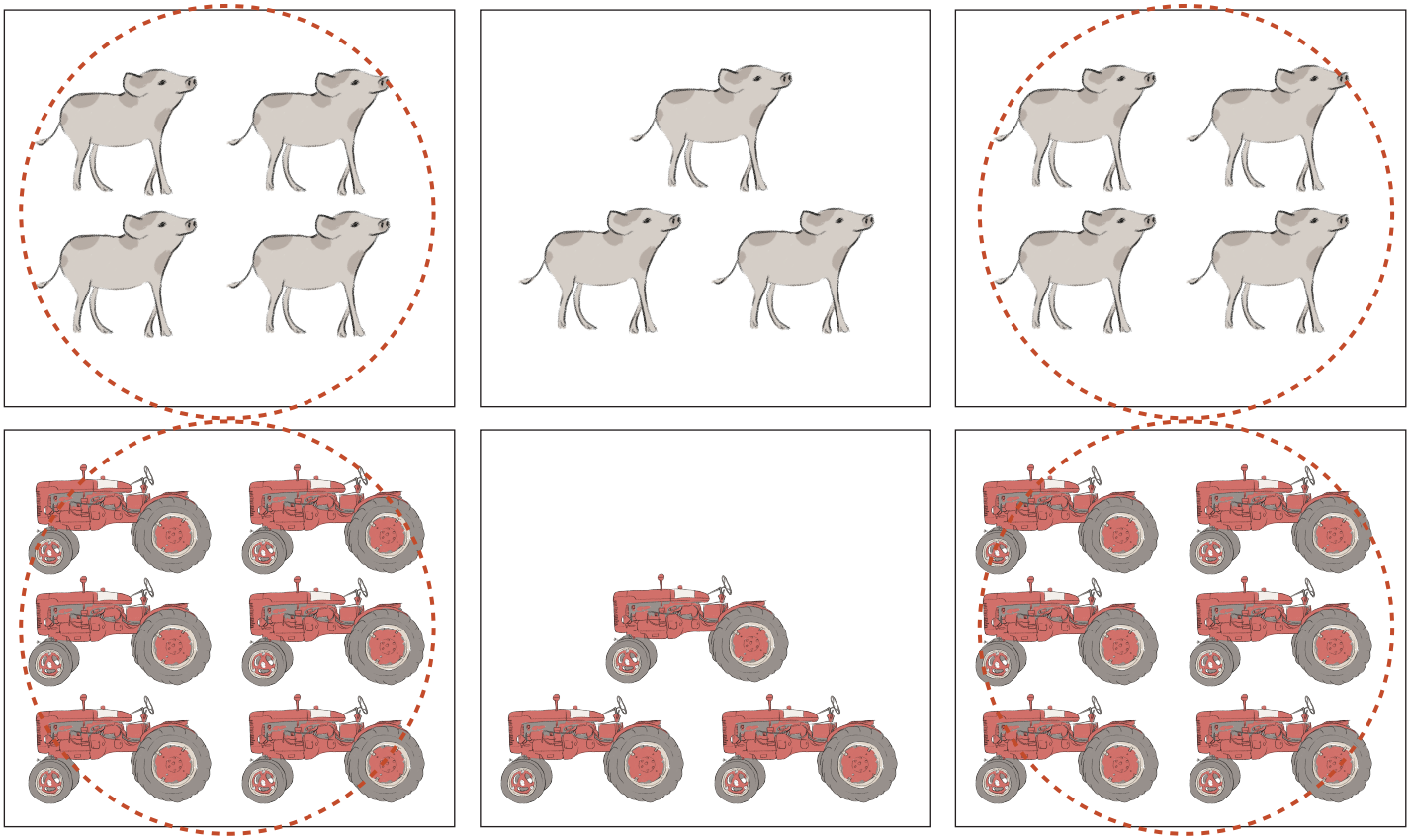

Directions: Count the farm animals and equipment on each card.
Circle the cards that have the same number.

© ThuVienTiengAnh.Com

Name _____ Date _____

Answers Counting Practice: 1-10

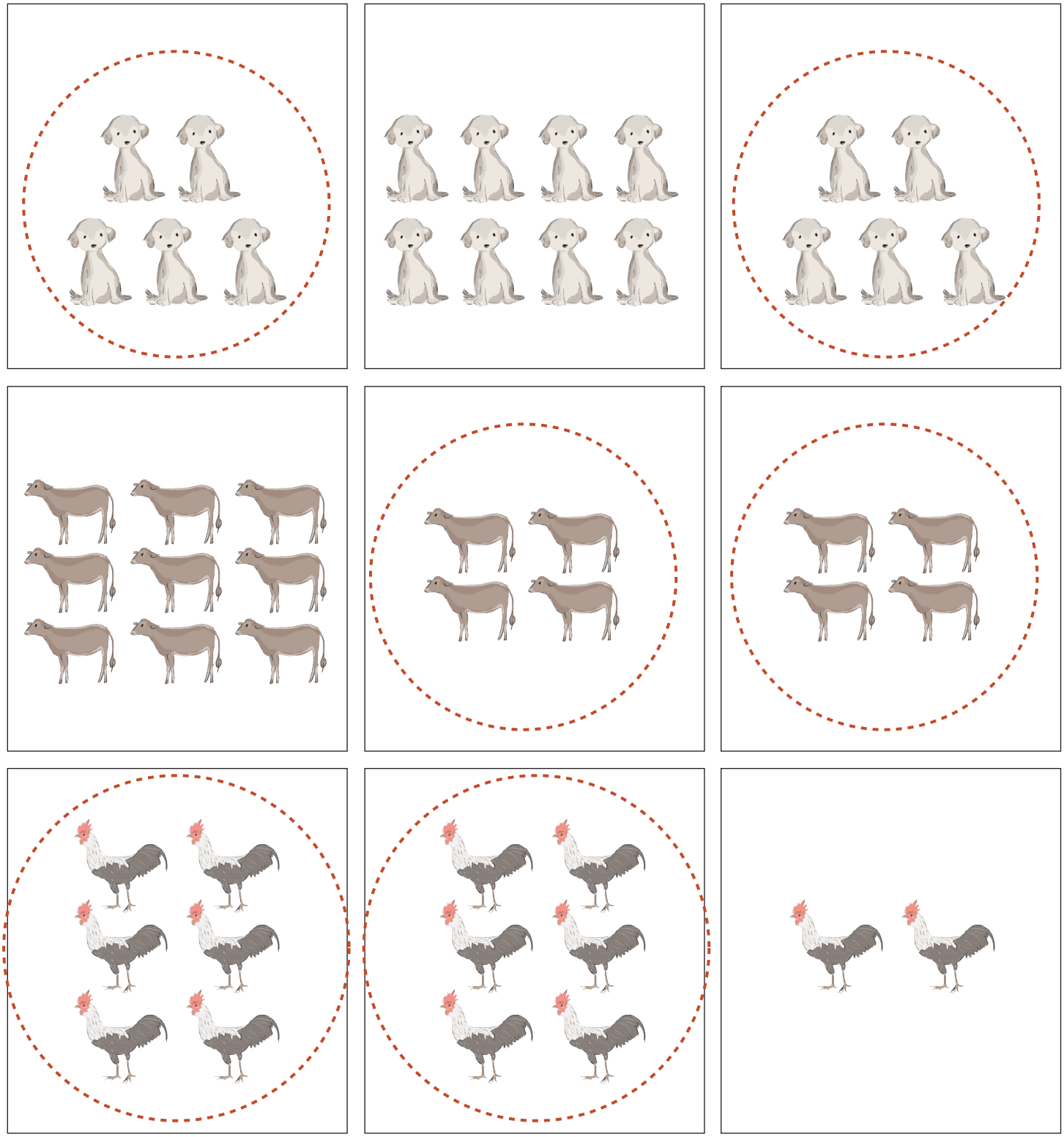

© ThuVienTiengAnh.Com