Name _____ Date _____

Fractions Practice: Equivalent Fractions

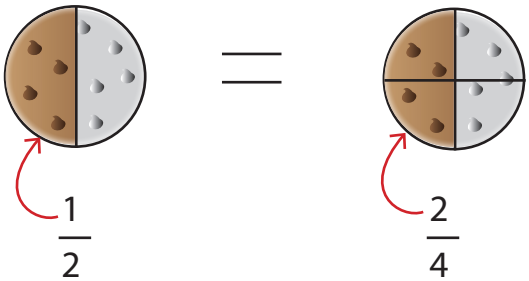

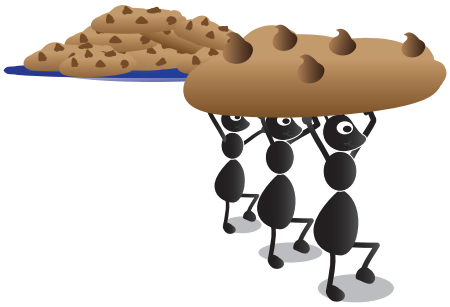

Color the cookie to show the equivalent fraction.
Write out the fraction each picture shows.

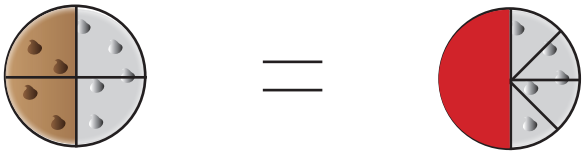

1. $\frac{2}{4}$ = $\frac{4}{8}$

Color each shape to show an equivalent fraction.
Write the fraction each shape shows.

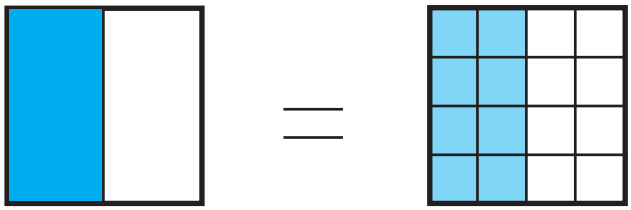

2.

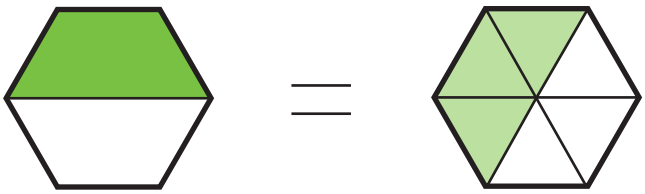

$\frac{1}{2}$ = $\frac{8}{16}$

3.

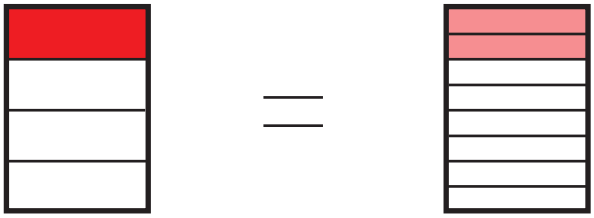

$\frac{1}{2}$ = $\frac{3}{6}$

4. $\frac{1}{4}$ = $\frac{2}{8}$

© ThuVienTiengAnh.Com