Answer Key

Easter Addition

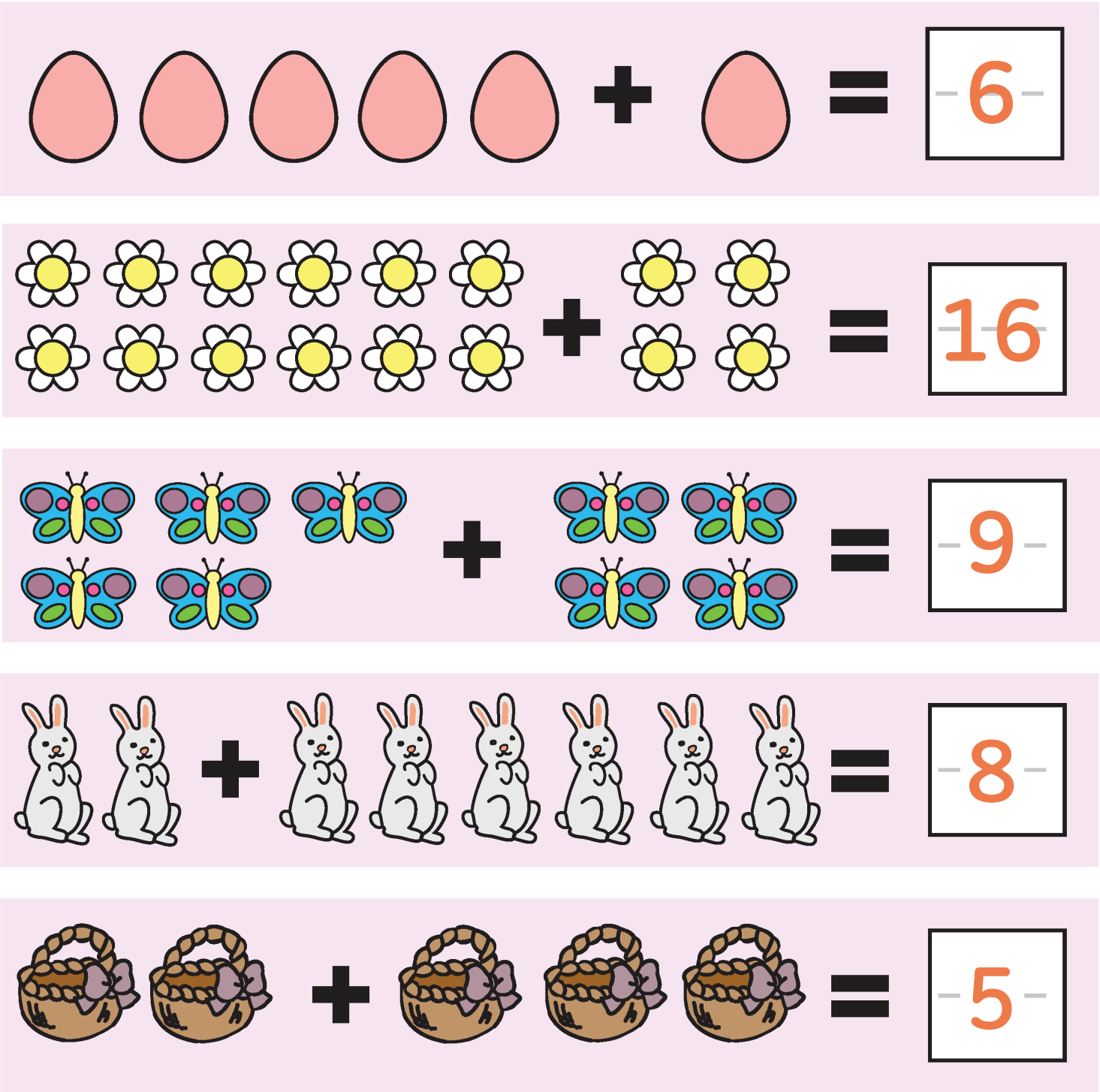

Add the Easter items. How many are there?
Write the total in the box.

© ThuVienTiengAnh.Com

Answer Key

Easter Addition

Help count the bunnies and chicks. How many are there?
Write the total in the box.

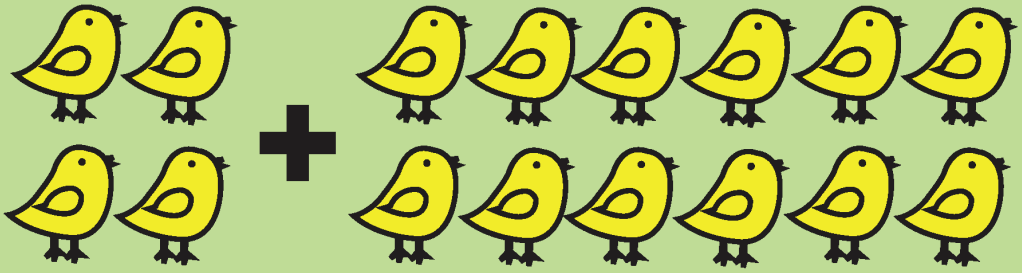

= 16

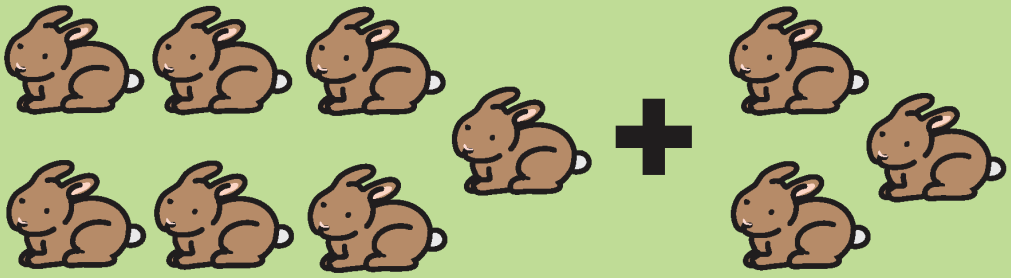

= 10

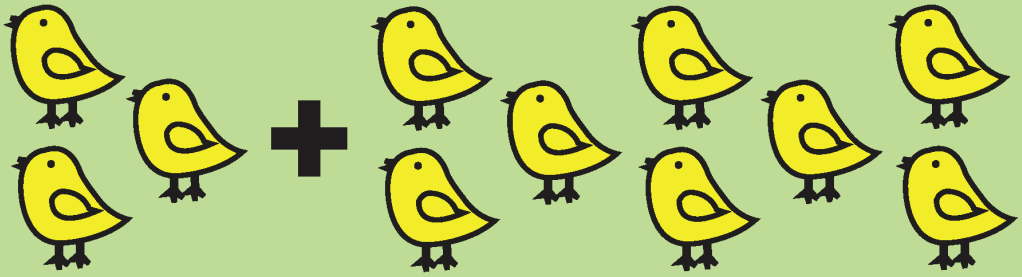

= 11

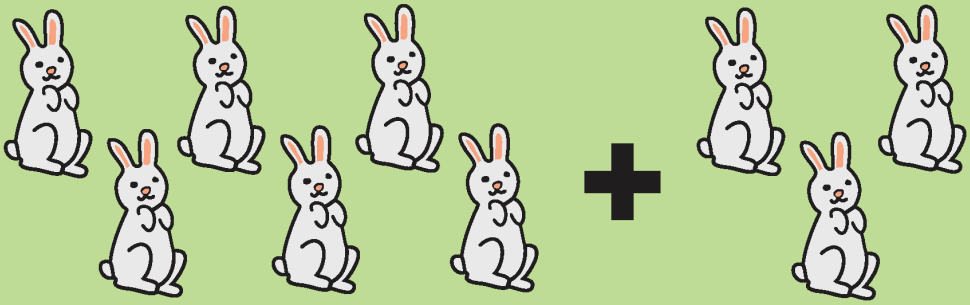

= 9

© ThuVienTiengAnh.Com

Answer Key

Easter Addition

Help count the Easter items. How many are there?
Write the total in the box.

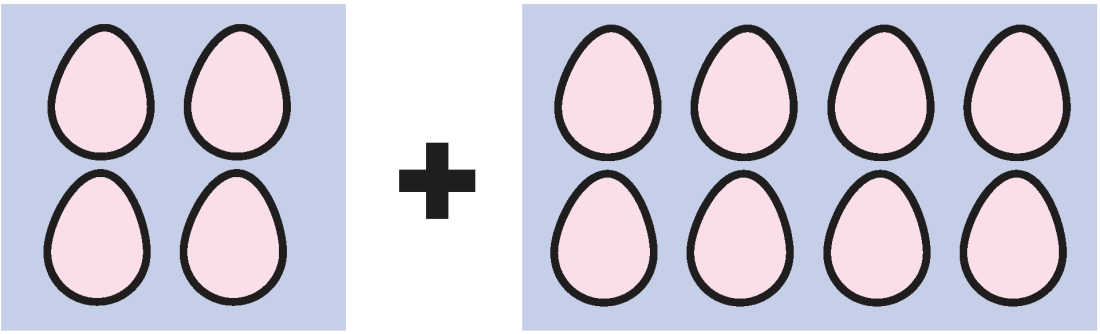

= 12

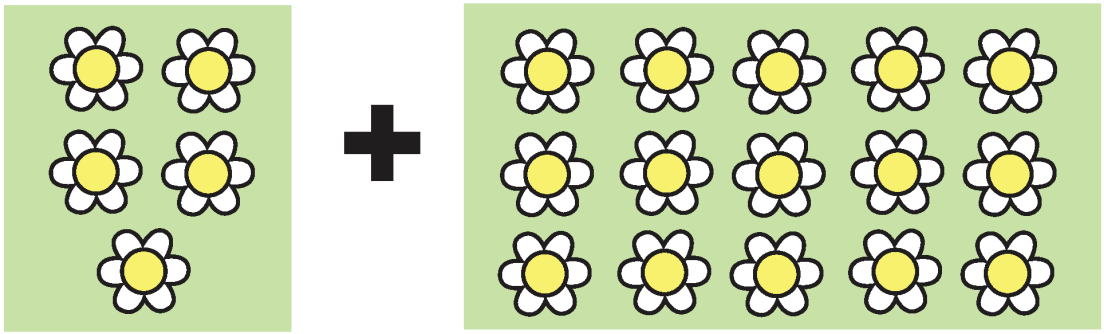

= 20

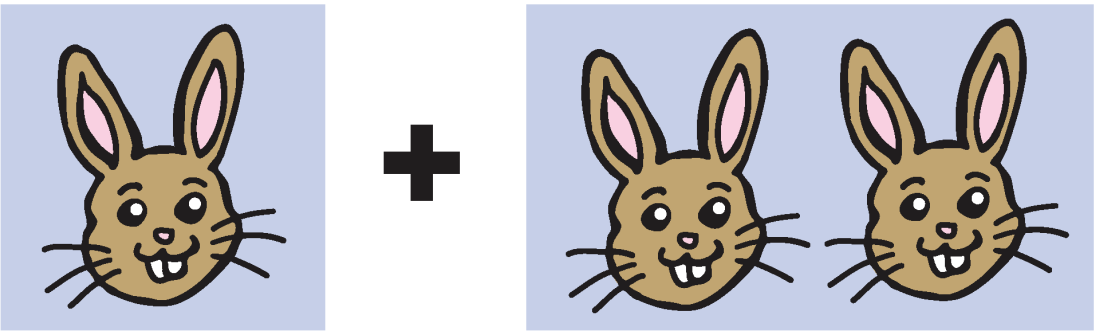

= 3

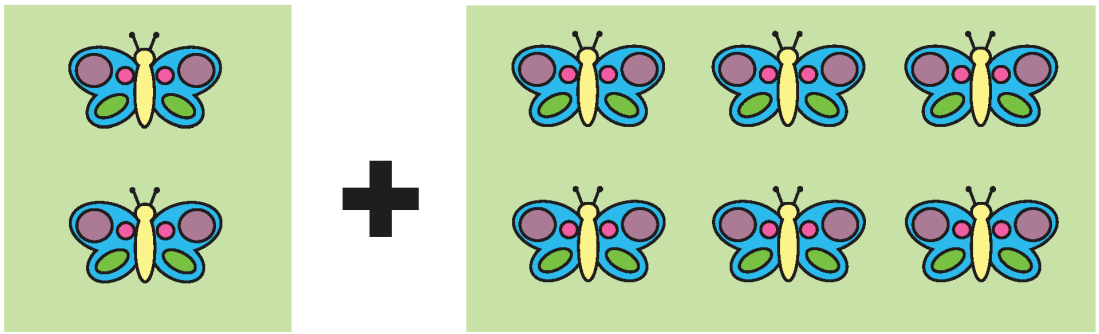

= 8

© ThuVienTiengAnh.Com