Division :

Find the Total Number of Groups

Directions: You can also use division to find the total number of groups.

1.

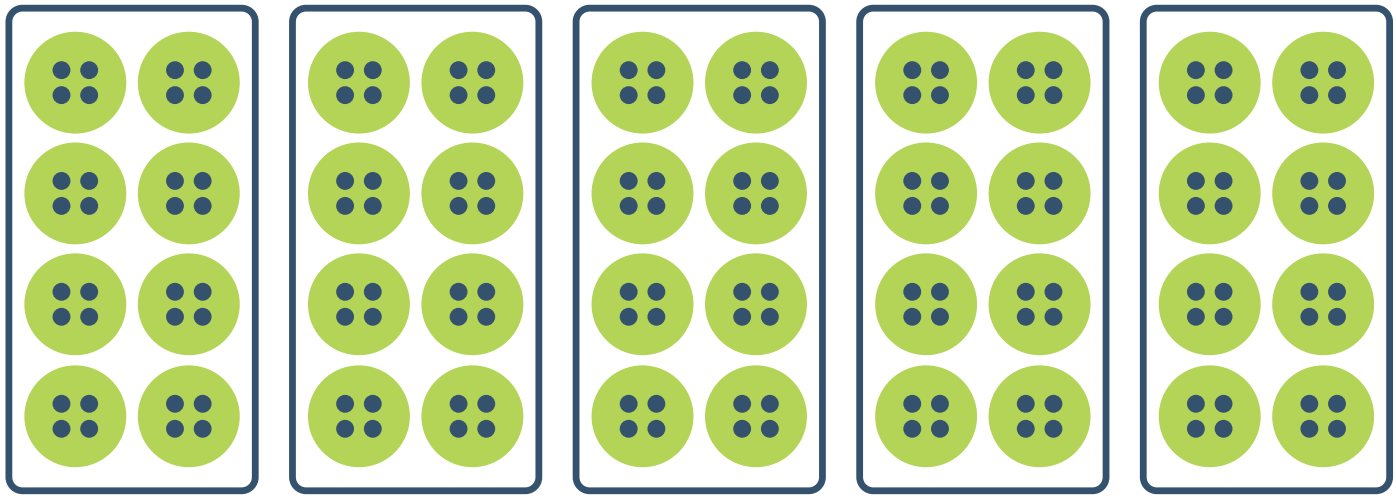

Divide 40 buttons into groups of 8.
   How many groups of button are there?

$40 \div 8 =$ 5

2.

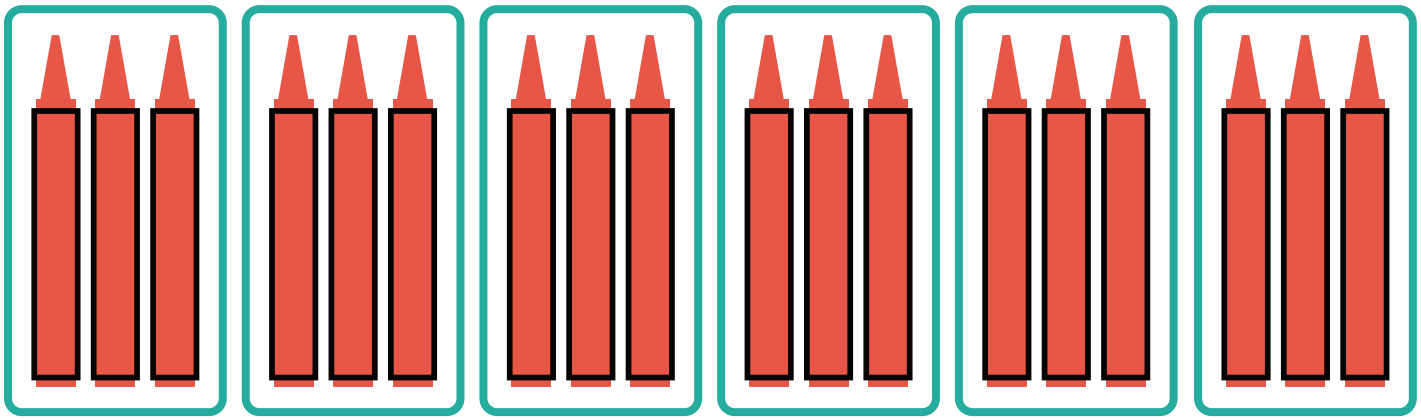

Divide the 18 crayons into groups of 3.
   How many groups of crayons are there?

$18 \div 3 =$ 6

© ThuVienTiengAnh.Com