Division :

Equal Groups: Division 2

Directions: Make equal groups. Then write a division sentence for each picture and solve.

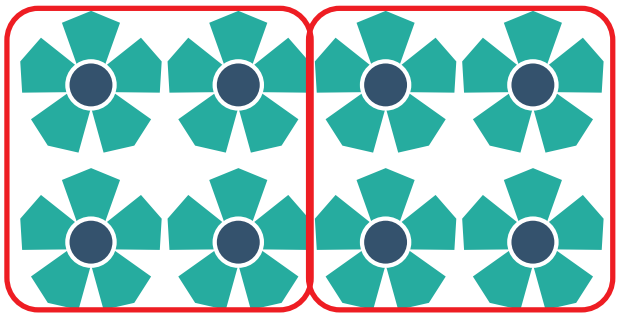

There are 8 flowers. Make groups of 4.

8 ÷ 4 = 2

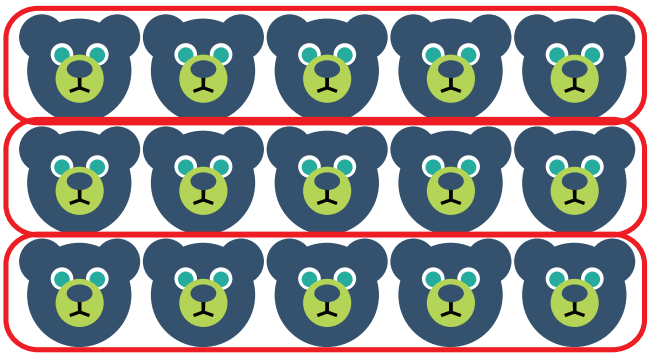

There are 15 bears. Make groups of 3.

15 ÷ 5 = 3

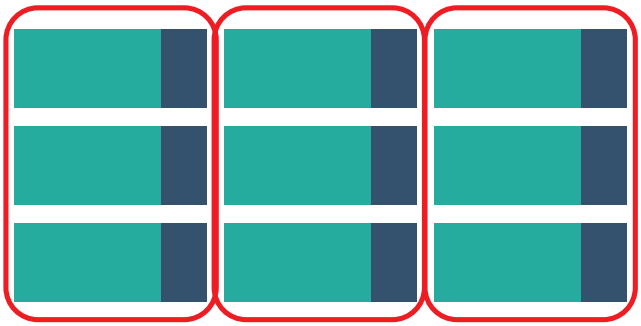

There are 9 bricks. Make groups of 3.

9 ÷ 3 = 3

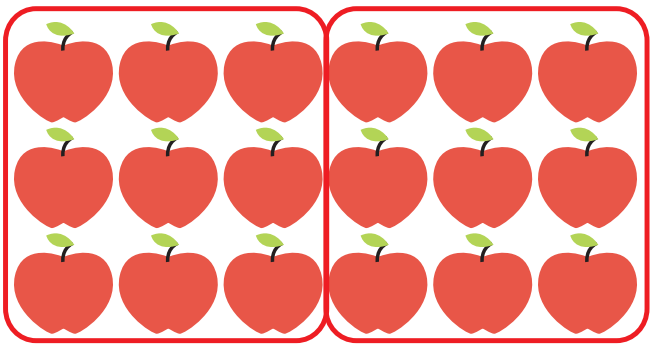

There are 18 apples. Make groups of 2.

18 ÷ 2 = 9

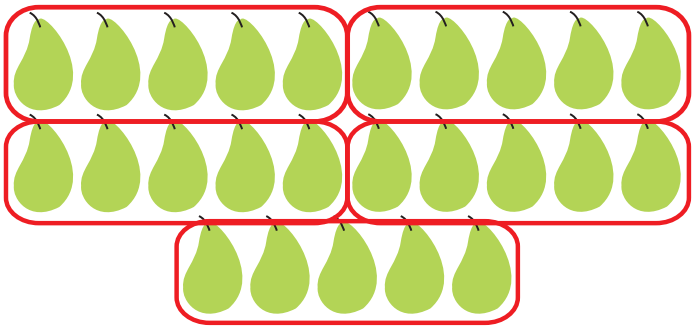

There are 25 pears. Make groups of 5.

25 ÷ 5 = 5

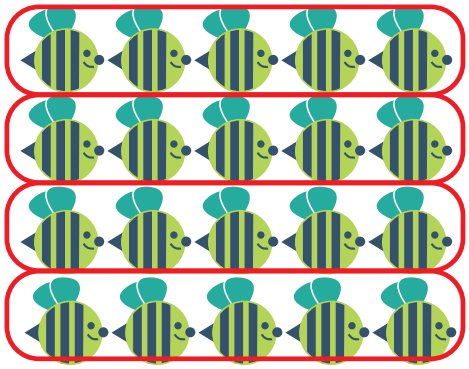

There are 20 bees. Make groups of 4.

20 ÷ 5 = 4

© ThuVienTiengAnh.Com