Answer Key

Cute Animal Graph

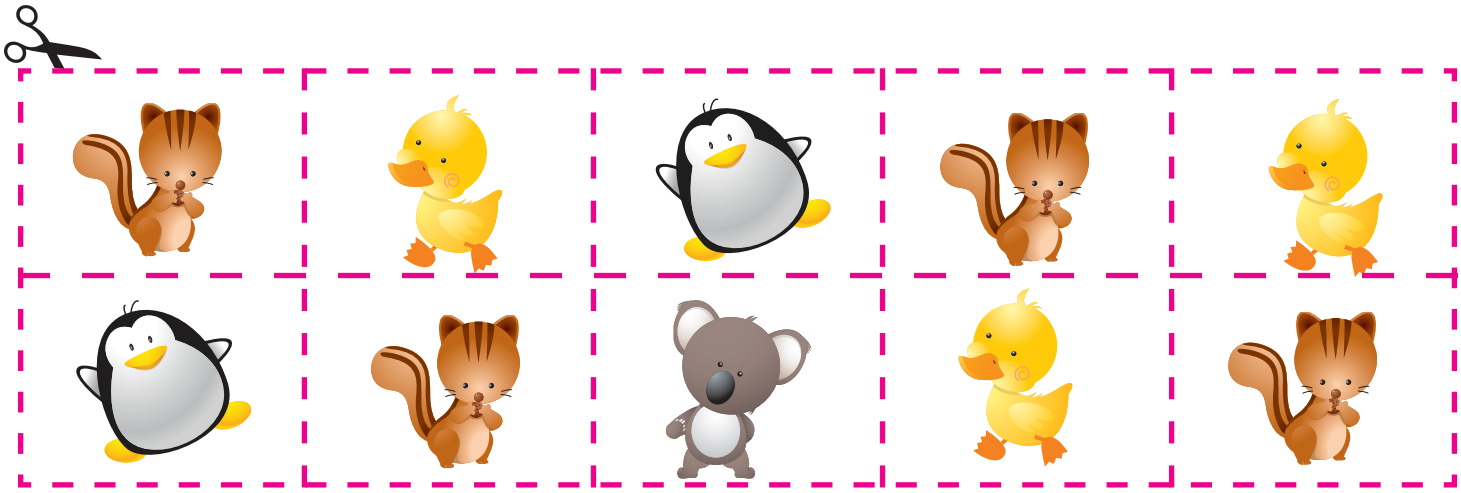

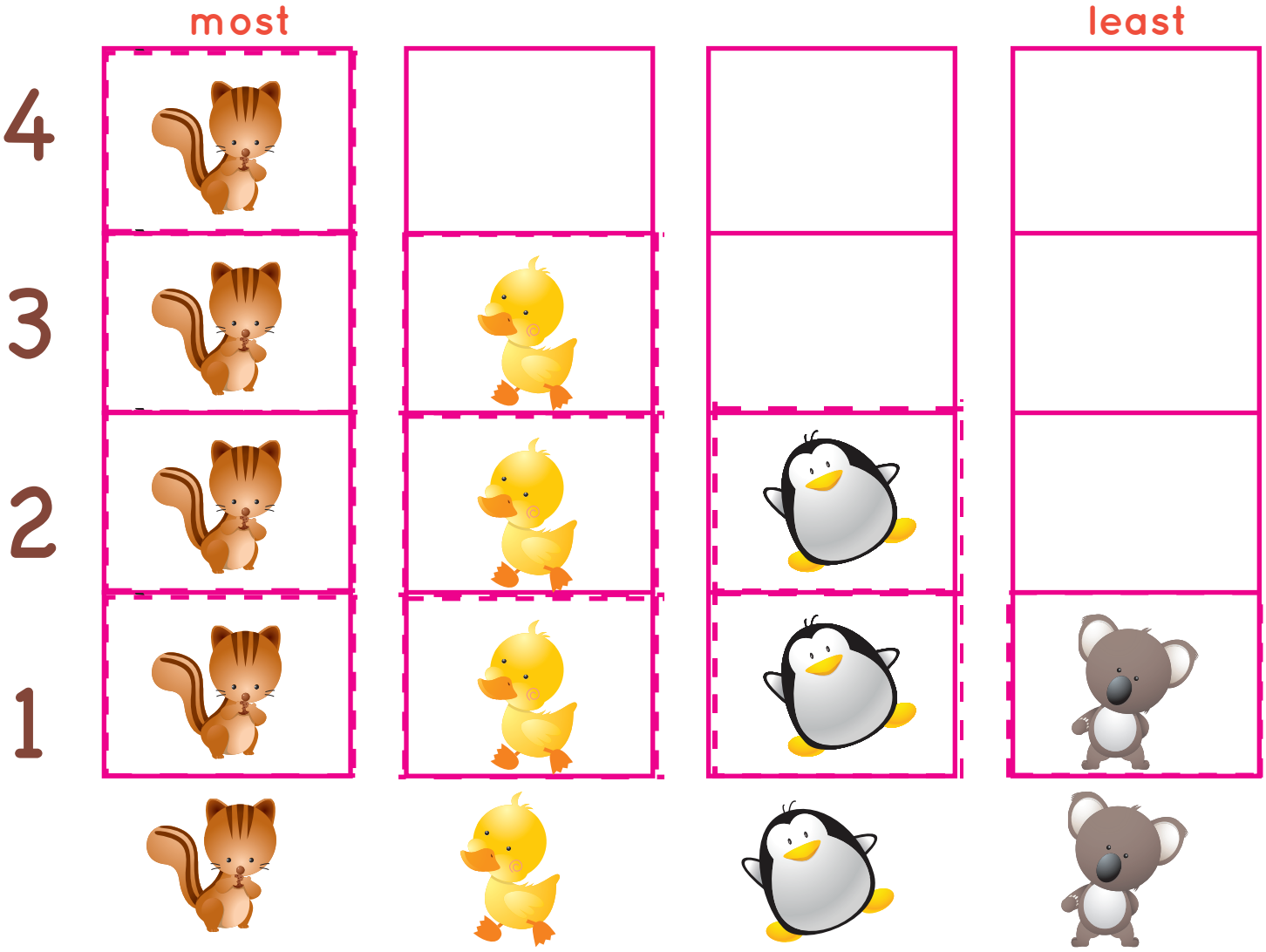

Cut out the animals and arrange each kind in a column.
Which row has the most? Which has the least?

© ThuVienTiengAnh.Com