Name: _____ Date: _____

ANSWERS

Counting Bird Addition

Count the birds to complete each addition problem. Then, trace the numbers and write your answers in the empty box.

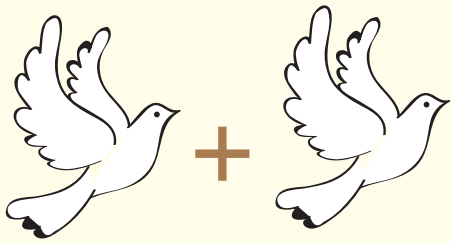

+ = **2**

1 + 1 = **2**

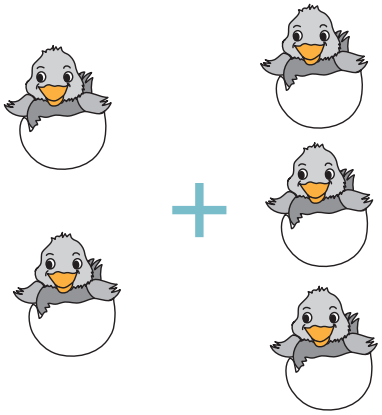

+ = **5**

2 + 3 = **5**

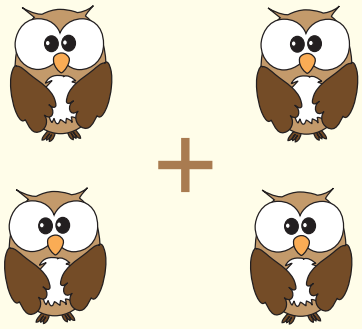

+ = **4**

2 + 2 = **4**

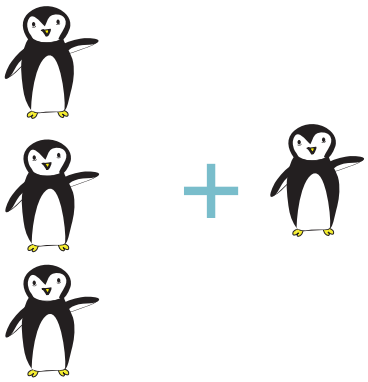

+ = **4**

3 + 1 = **4**

© ThuVienTiengAnh.Com