Answers

Count by Twos

Fill in the missing numbers on the bubbles.

2	4	6	8
10	12	14	16
18	20	22	24
26	28	30	32

If there were three more bubbles, what number would be on the last bubble?

38

© ThuVienTiengAnh.Com