Name _____ Date _____ Answer Key

Coordinate Challenge: Treasure Hunt

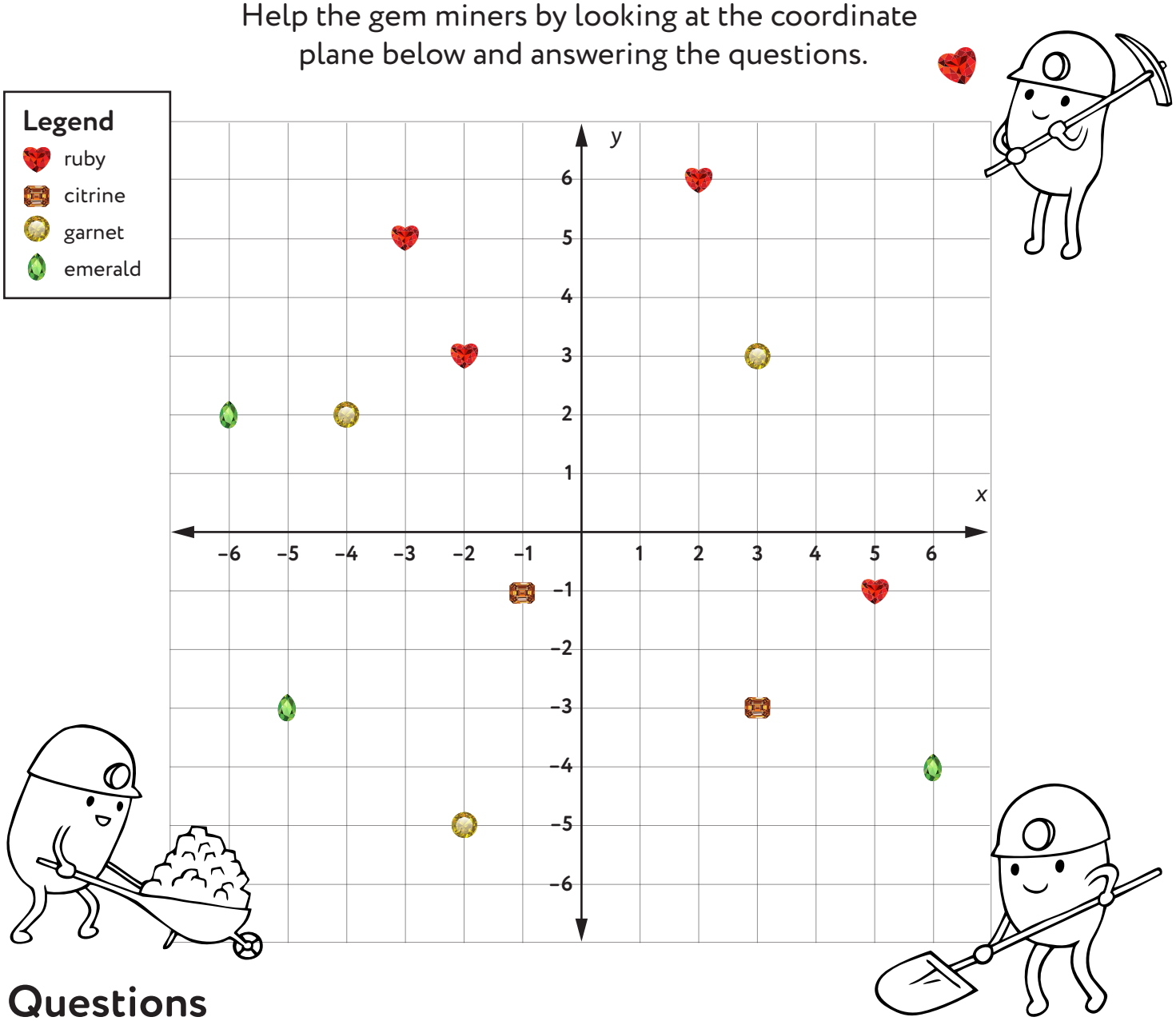

Help the gem miners by looking at the coordinate plane below and answering the questions.

Questions

1. What treasure is located at (5, −1)? ruby

2. What treasure is located at (−2, −5)? garnet

3. What treasure is located at (6, −4)? emerald

4. Write the coordinates of both the citrine. (3,−3) and (−1,−1)

5. Which quadrant has the most treasure in it? Quadrant II

© ThuVienTiengAnh.Com