Name _____ Date _____

Comparing Arrays

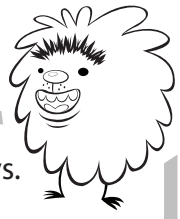

Directions: Solve the multiplication problems by drawing an array. Then, compare the arrays.

1.

Problem A	**Problem B**
Shailvi has 4 packs of pencils. Each pack has 6 pencils inside. How many pencils does Shailvi have in all?	Shailvi has 6 packs of pencils. Each pack has 4 pencils inside. How many pencils does Shailvi have in all?
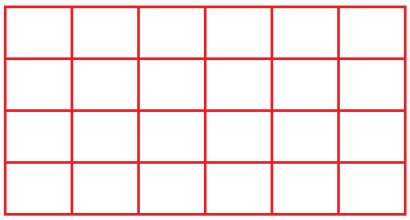	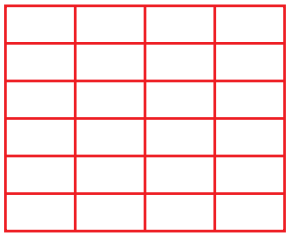

2.

Problem A	**Problem B**
Raquel's soccer league has 5 teams. Each team has 7 players. How many total players are in the league?	Raquel's soccer league has 7 teams. Each team has 5 players. How many total players are in the league?
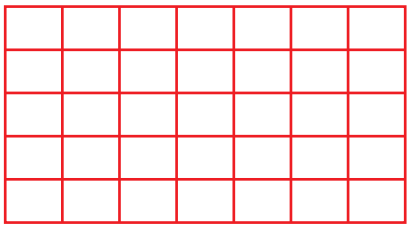	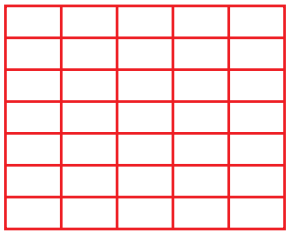

3.

Problem A	**Problem B**
Aroon baked 9 cookies. Each cookie has 3 chocolate chips. How many chocolate chips are there?	Aroon baked 3 cookies. Each cookie has 9 chocolate chips. How many chocolate chips are there?
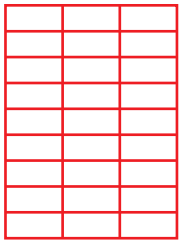	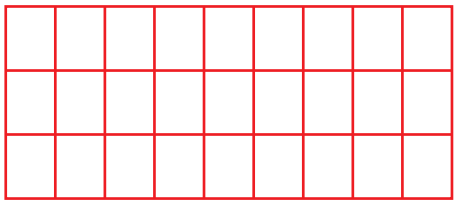

© ThuVienTiengAnh.Com