Answer Key

Comparing 2D Shapes

Name _____

Date _____

Fill in the missing information in the table.
Remember, vertices are corners.

Shape	Name	Number of Edges	Number of Vertices
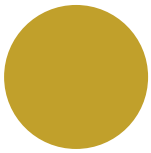	Circle	0	0
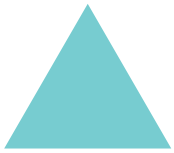	Triangle	3	3
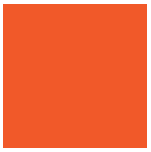	Square	4	4
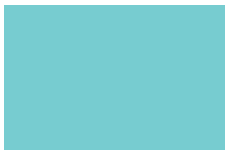	Rectangle	4	4
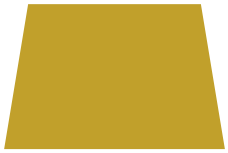	Trapezoid	4	4
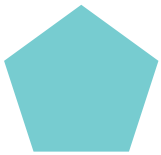	Pentagon	5	5
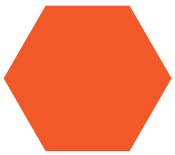	Hexagon	6	6

© ThuVienTiengAnh.Com