Name _____ Date _____ Answer Key

Clock Work #7

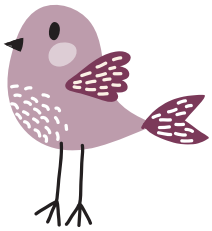

Write in the times shown on each clock below.

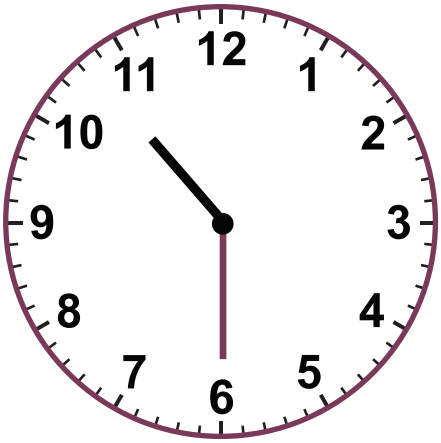

10:30

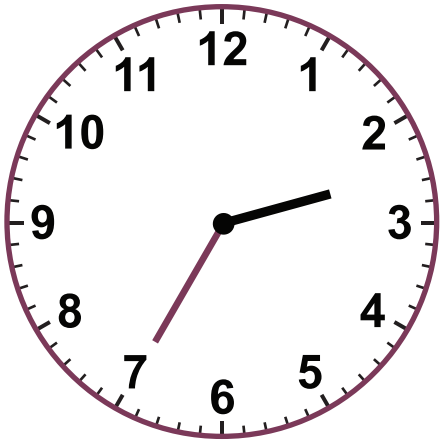

2:35

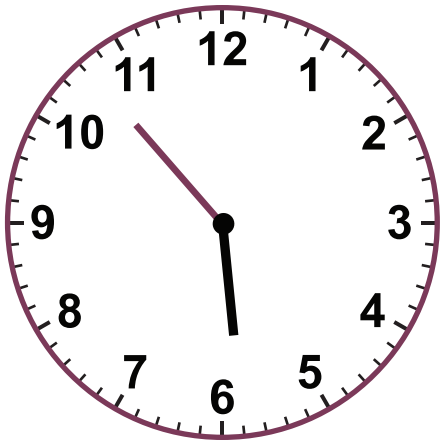

5:53

Draw the hands on each clock to show the times below.

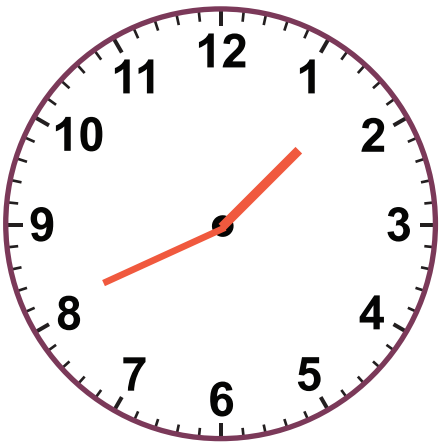

1:41

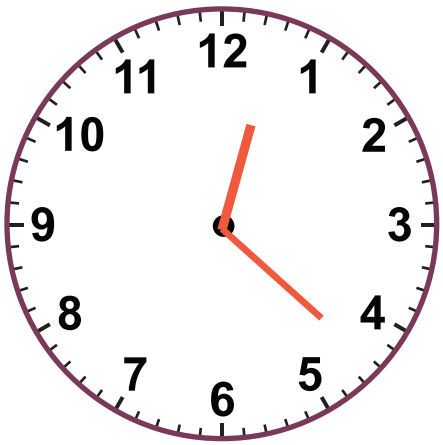

12:22

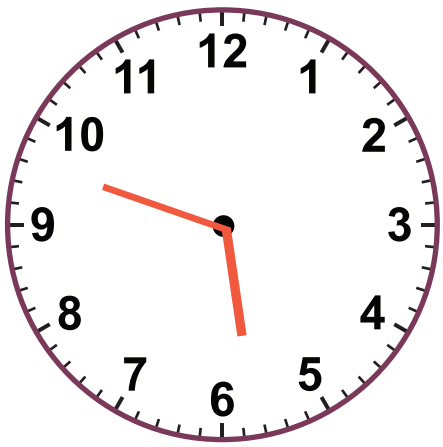

5:48

© ThuVienTiengAnh.Com