Name _____ Date _____ Answer Key

Clock Work #6

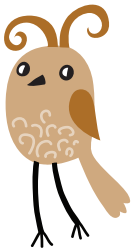

Write in the times shown on each clock below.

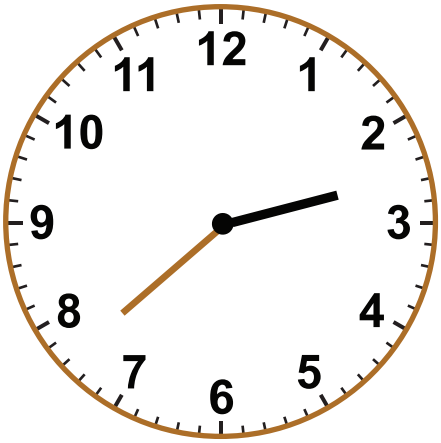

2:38

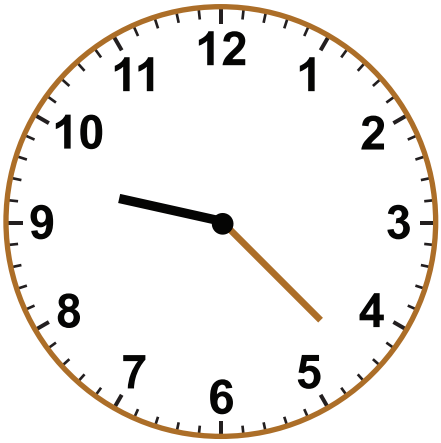

9:23

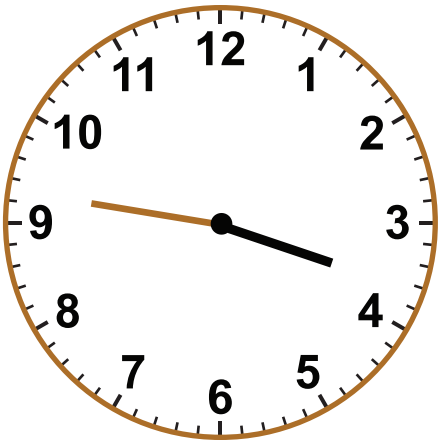

3:46

Draw the hands on each clock to show the times below.

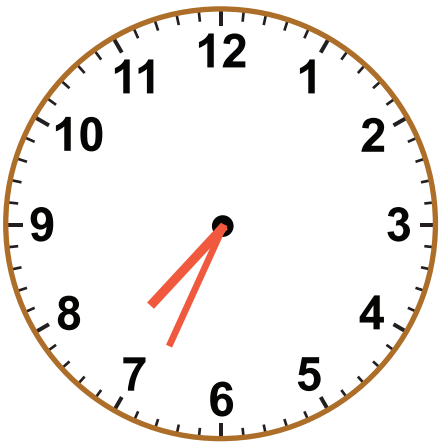

7:34

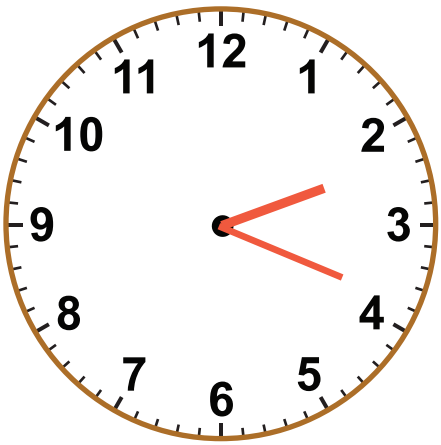

2:19

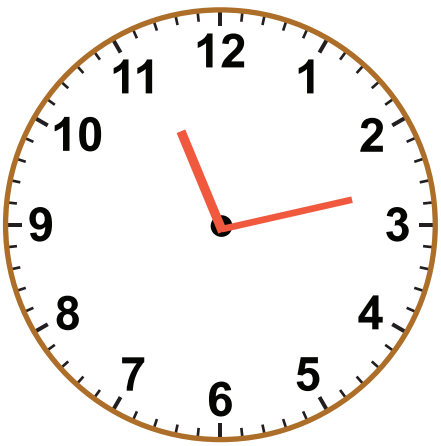

11:13

© ThuVienTiengAnh.Com