Name _____ Date _____ Answer Key

Clock Work #3

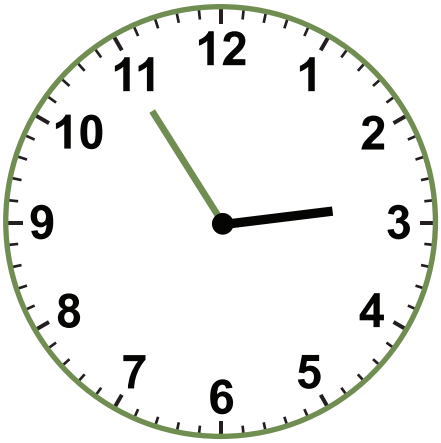

Write in the times shown on each clock below.

2:55

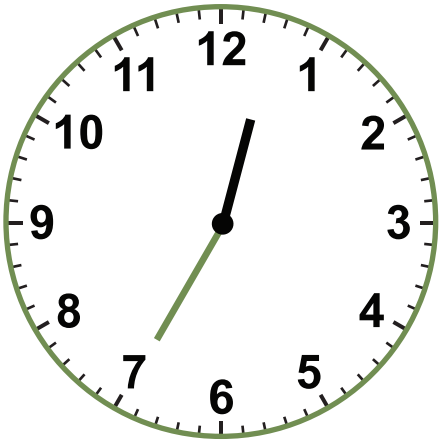

12:35

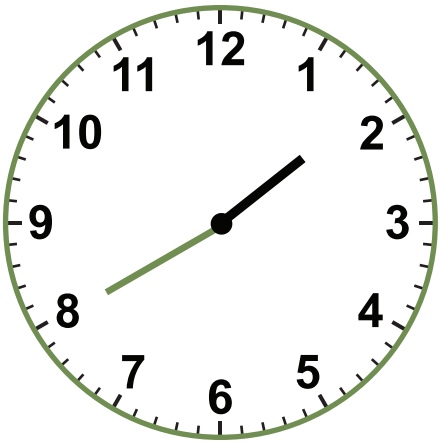

1:40

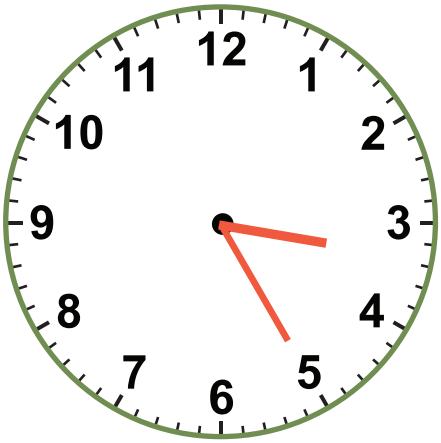

Draw the hands on each clock to show the times below.

3:25

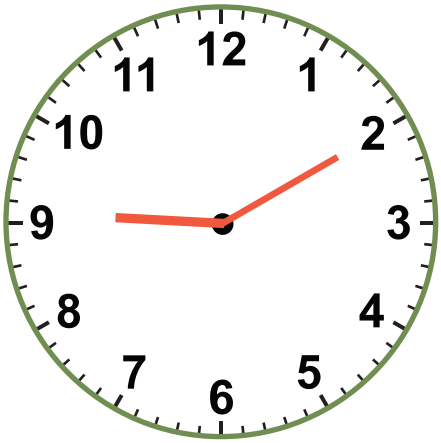

9:10

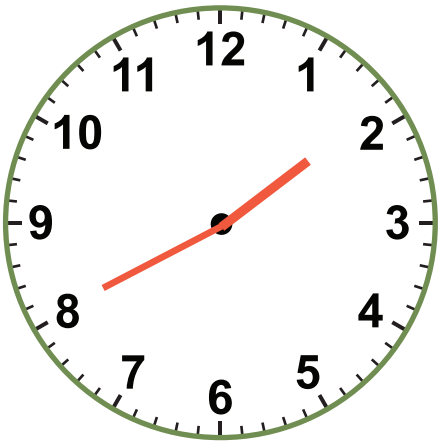

1:40

© ThuVienTiengAnh.Com