Name _____ Date _____ Answer Key

Clock Work #1

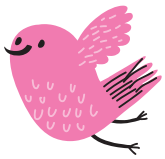

Write in the times shown on each clock below.

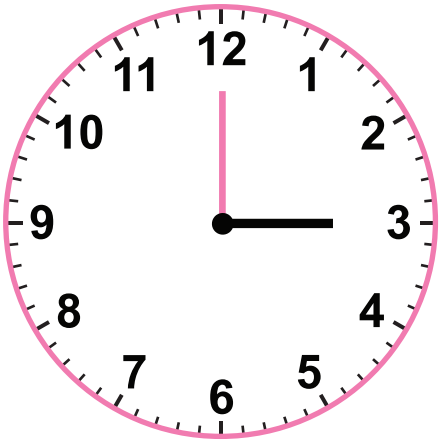

3:00

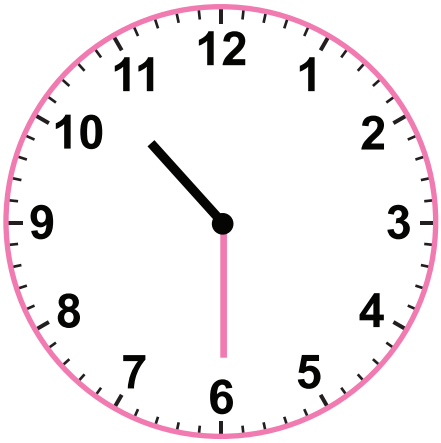

10:30

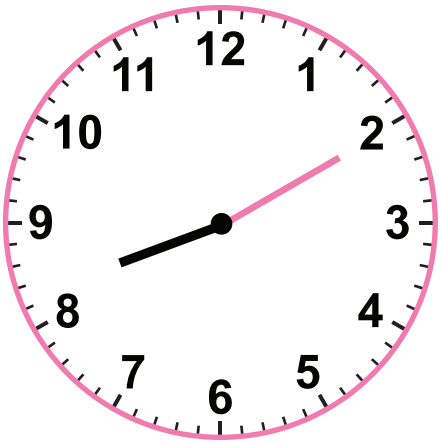

8:10

Draw the hands on each clock to show the times below.

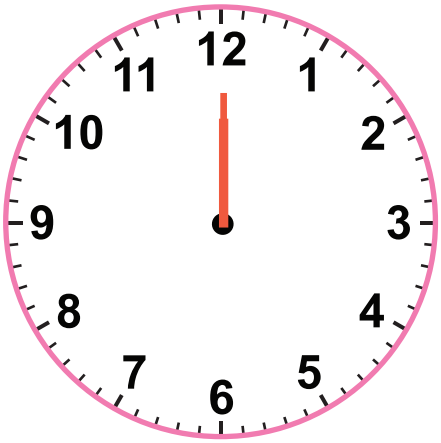

12:00

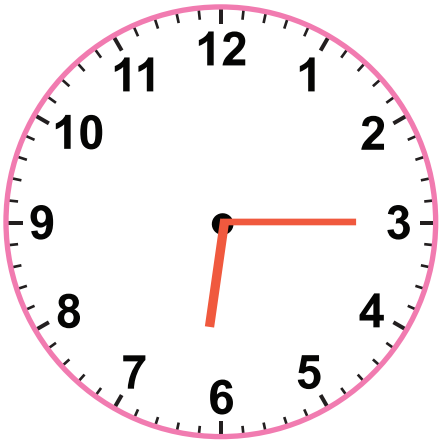

6:15

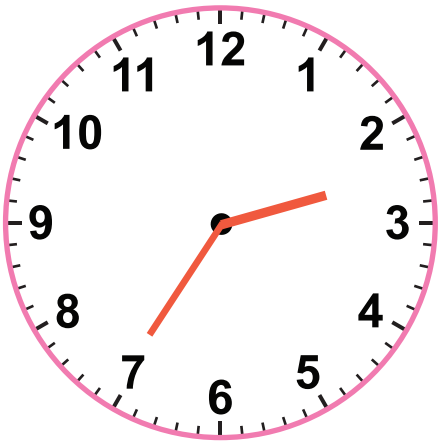

2:35

© ThuVienTiengAnh.Com